Challenge

1) Use <, > or = to make these statements correct.

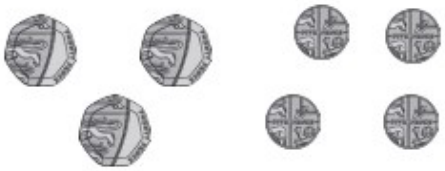		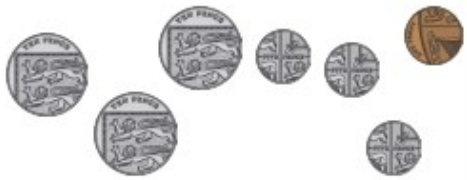
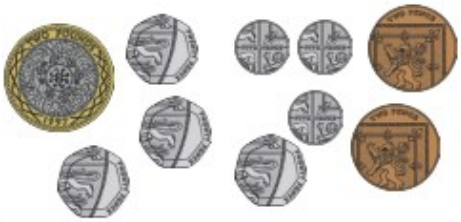		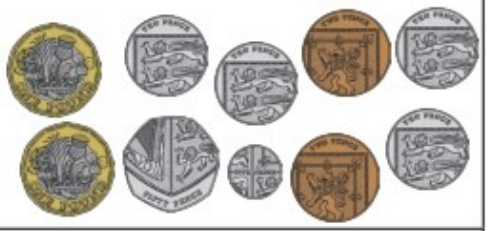
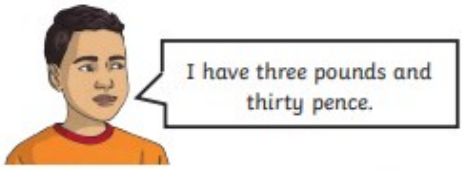		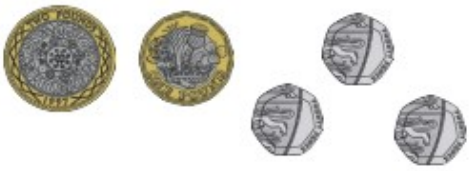
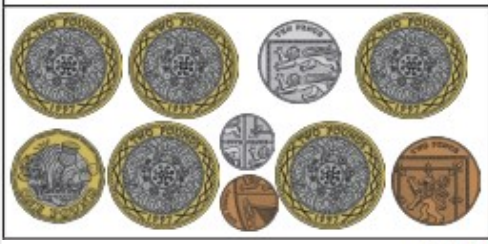		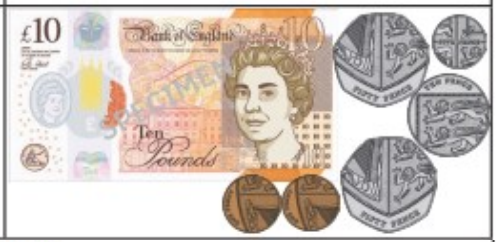
Complete this statement.		
	<	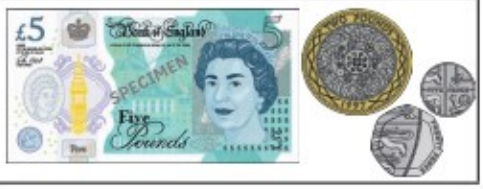

2)

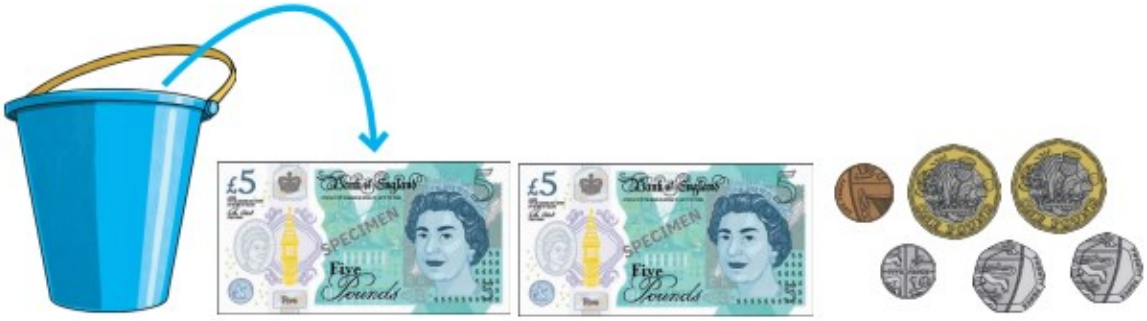

How much money has been collected in the charity bucket? _____

Challenge answers

1)

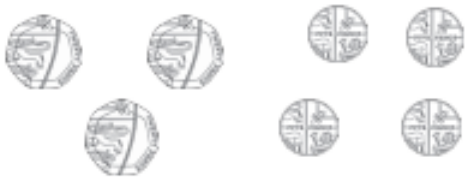	>	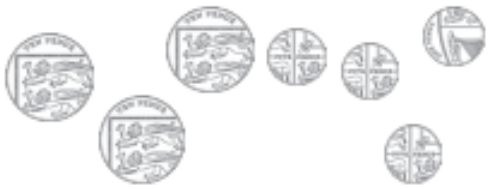
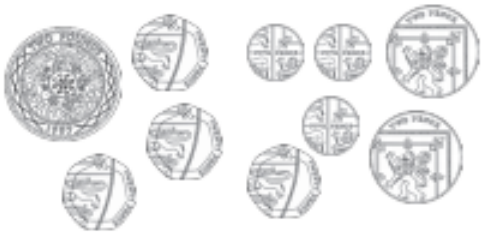	=	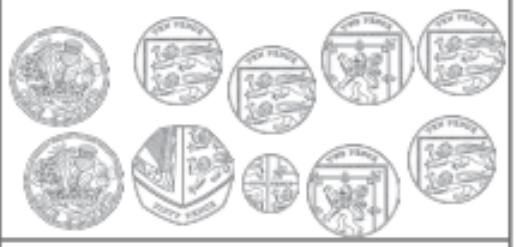
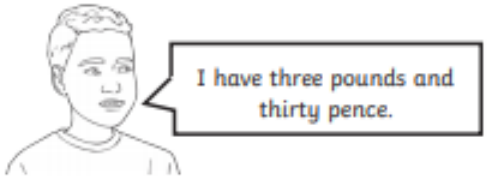	<	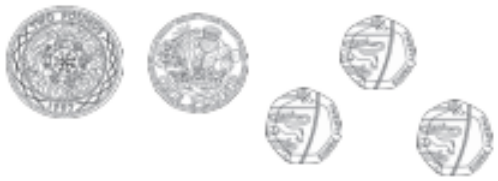
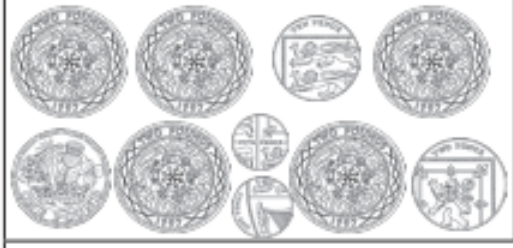	>	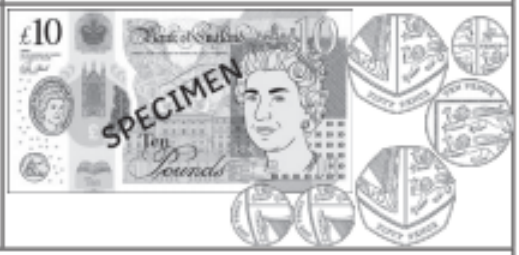
Complete this statement.		
Any amount of coins and notes with a total less than £7 and 25 pence.	<	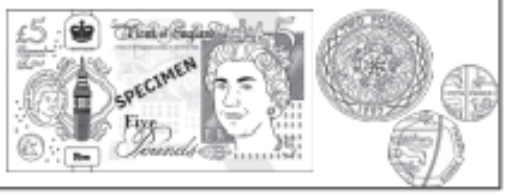

2) *£12 and 46 pence*