Independent Task

Question 1

Using the place value grid, complete the following equations.

Remember, draw on the Deines if it will help you!

Thousands	Hundreds	Tens	Ones

4323 + 10 = ☐ 4323 + 100 = ☐ 4323 + 1000 = ☐

Independent Task

Question 2

Using the place value grid, complete the following equations.

Remember, draw on the Deines if it will help you!

Thousands	Hundreds	Tens	Ones

7982 + 10 = ☐ 7982 + 100 = ☐ 7982 + 1000 = ☐

Independent Task

Question 3

Complete the following function machine!

6194 → + 10 → ☐

Independent Task

Question 4

Complete the following function machine!

4960 → + ? → 5060

Independent Task

Question 5

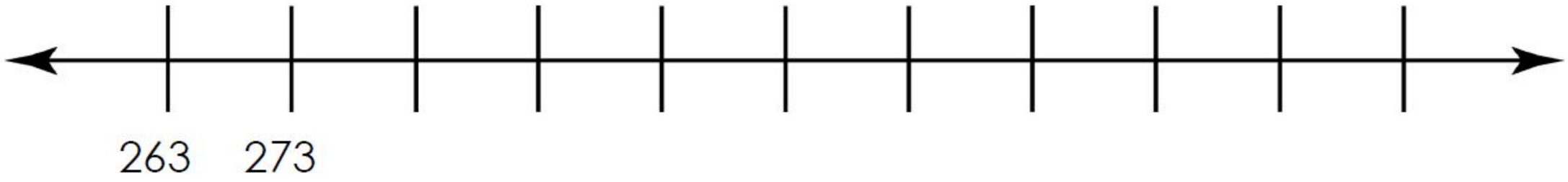

Finish the number line.

Remember, draw on the Deines if it will help you!

Thousands	Hundreds	Tens	Ones

Independent Task

Question 6

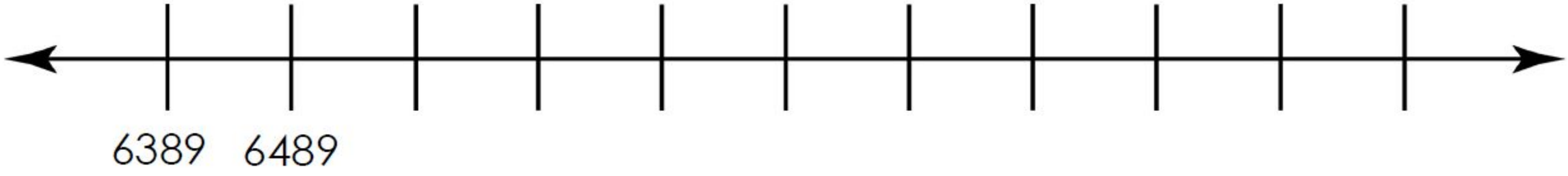

Finish the number line.

Remember, draw on the Deines if it will help you!

Thousands	Hundreds	Tens	Ones