Learning Objective: I can add and subtract 10.

1) I am thinking of a number, 10 more than my number is 56 and 10 less than my number is 36. What is my number, can your draw a diagram using the dienes/base 10?

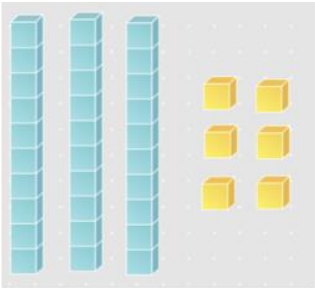

10 less than is 36.

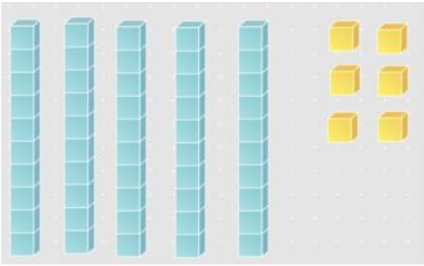

10 more than is 56.

2) I am thinking of a number, 10 more than my number is 92 and 10 less than my number is 72. What is my number, can your draw a diagram using the dienes/base 10?

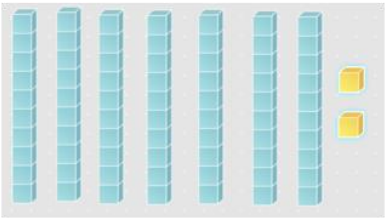

10 less than is 72.

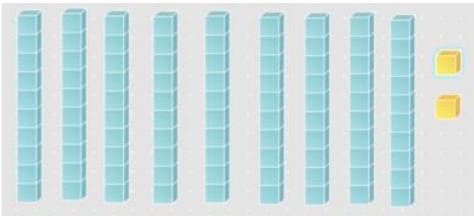

10 more than is 92.

3) Can you solve these column addition and subtraction questions?

a.				b.		
	1	4			1	4
+	1	0		-	1	0
c.				d.		
	5	4			5	4
+	1	0		-	1	0
e.				f.		
	9	6			9	6
+	1	0		-	1	0