WORLD BOOK DAY

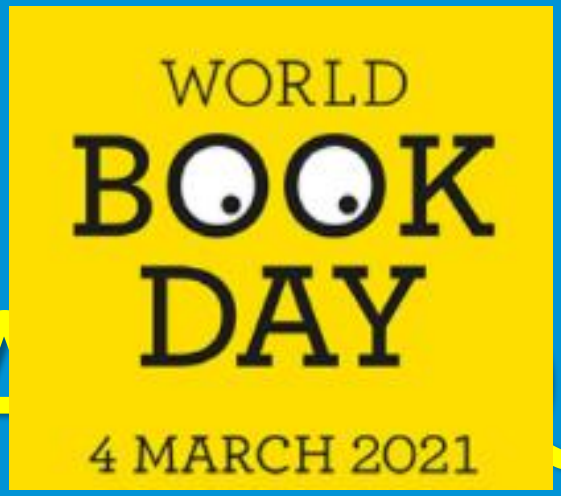

MA UIZ

WORLD BOOK DAY
4 MARCH 2021

WORLD BOOK DAY

QUESTION 1

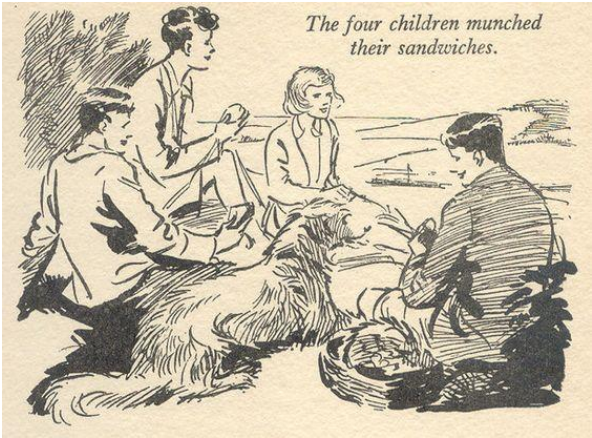

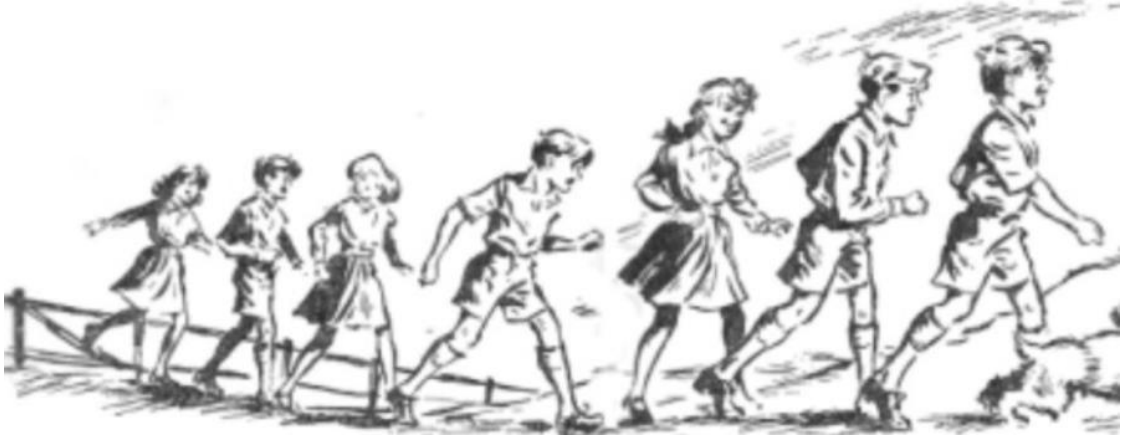

If the Secret Seven and the Famous Five all went to buy new school shoes together, how many school shoes would they need?

WORLD BOOK DAY

QUESTION 2

Miss _____ and Mr _____ are both reading books.

Miss _____’s book has 350 pages inside.

Mr _____ ‘s book has 225 pages inside.

How many pages will they read altogether?

WORLD BOOK DAY
4 MARCH 2021

WORLD BOOK DAY

QUESTION 3

Harry Potter travels to Hogwarts on a train from Platform 9 and ¾.

Which of these is NOT an equivalent fraction to ¾?

12/24	**9/12**	**30/40**	**18/24**

WORLD BOOK DAY
4 MARCH 2021

WORLD BOOK DAY

QUESTION 4

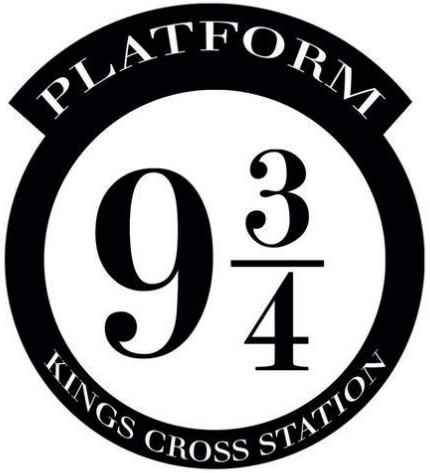

How would you write 9 and ¾ as an improper fraction?

Can you draw it as a bar model?

WORLD BOOK DAY
4 MARCH 2021

WORLD BOOK DAY

QUESTION 5

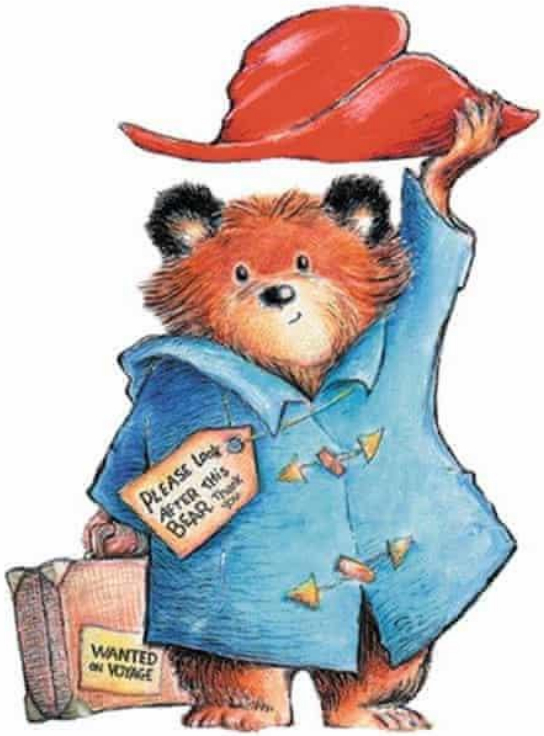

Paddington Bear was born in 1956.

He has two birthdays (like the Queen), one is on the 25th December and the other is on the 25th June.

How old is he today?

WORLD BOOK DAY
4 MARCH 2021

WORLD BOOK DAY

QUESTION 6

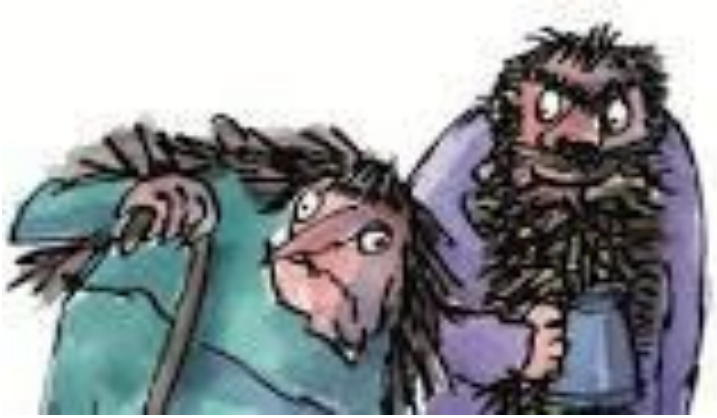

Read this extract from The Twits by Roald Dahl.

"A person who has good thoughts cannot ever be ugly. If you have good thoughts they will shine out of your face like sunbeams and you will always look lovely.''

What fraction of the words are adjectives?

WORLD BOOK DAY
4 MARCH 2021

WORLD BOOK DAY

QUESTION 7

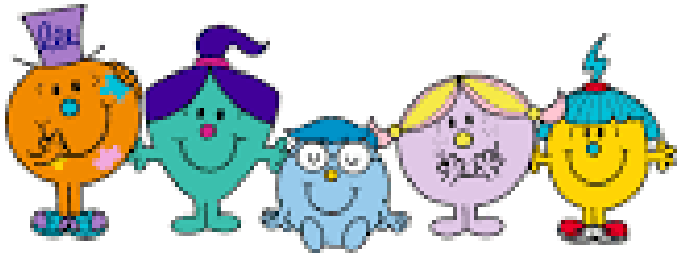

There are 85 Mr Men and Little Miss characters.

If the characters were to split into 5 classes at _____ School, how many would be in each?

WORLD BOOK DAY
4 MARCH 2021

WORLD BOOK DAY

QUESTION 8

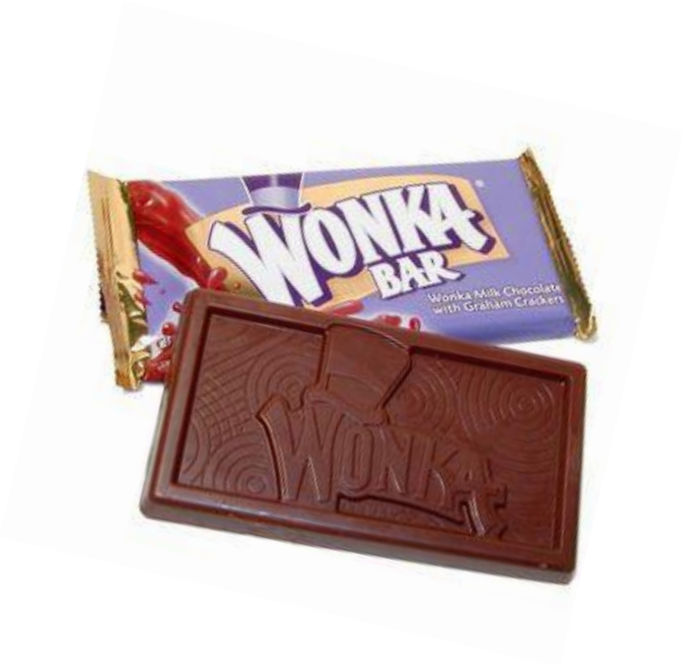

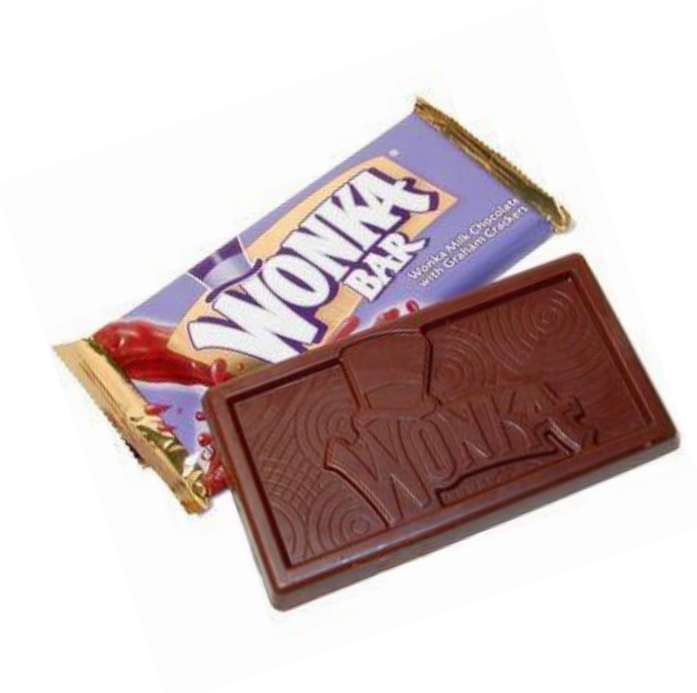

If Willy Wonka makes 50 bars of chocolate in a day, how many bars would he make in…

A) A week?

B) A month?

C) A year?

WORLD BOOK DAY
4 MARCH 2021

WORLD BOOK DAY

QUESTION 9

Little Red Riding Hood bakes 60 cupcakes. The wolf steals half of them.

A) How many are left for Little Red to share with her Grandma?

B) How many do they get each if they share them equally?

WORLD BOOK DAY
4 MARCH 2021

WORLD BOOK DAY

QUESTION 10

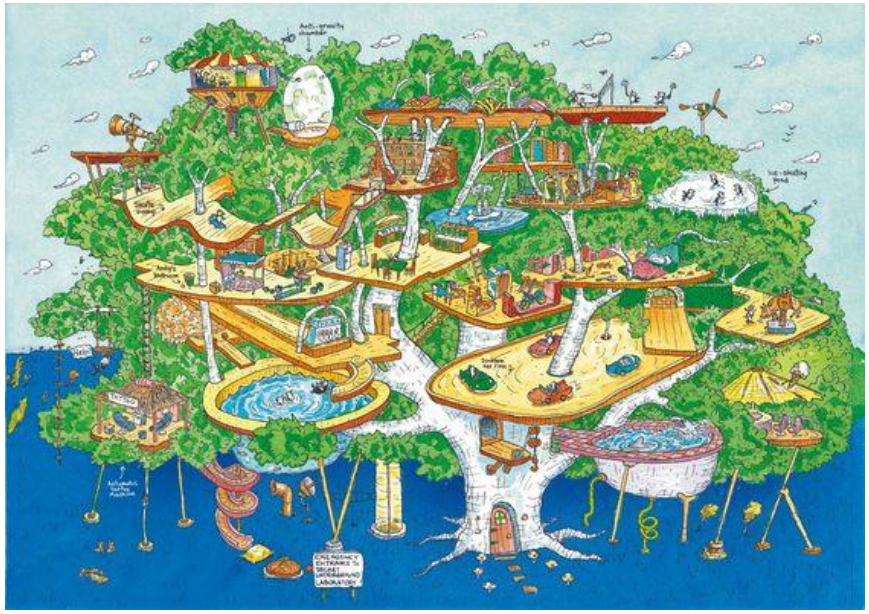

If the 13 Story Tree House finishes up as 130 Story Tree House, how many NEW stories have been built?

WORLD BOOK DAY

QUESTION 11

The tree in the Magic Faraway Tree grows an average of 8cm a day.

How many cm does it grow in 12 days?

WORLD BOOK DAY
4 MARCH 2021

WORLD BOOK DAY

QUESTION 12

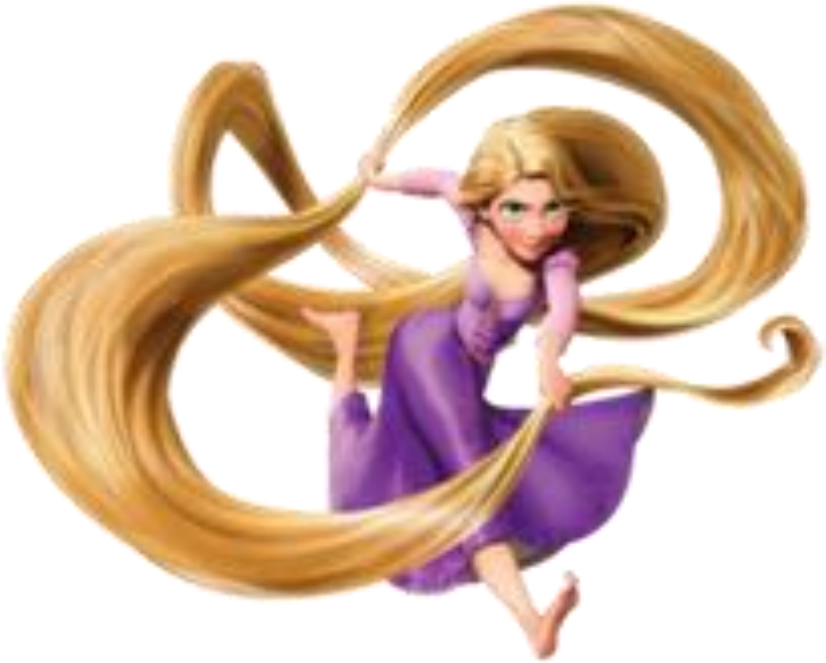

If Rapunzel's hair was 23m long and the witch chopped off 15m, how much is left?

WORLD BOOK DAY

QUESTION 13

The school cook used 500g of chocolate to make a cake for Bruce Bogtrotter.

She used 3 times as much butter and 4 times as much flour.

How many grams of each did she use?

WORLD BOOK DAY
4 MARCH 2021

WORLD BOOK DAY

QUESTION 14

The wardrobe in The Lion, the Witch and the Wardrobe is 45cm deep.

It is 3 times as tall as it is deep.

How tall is it?

WORLD BOOK DAY
4 MARCH 2021

WORLD BOOK DAY

QUESTION 15

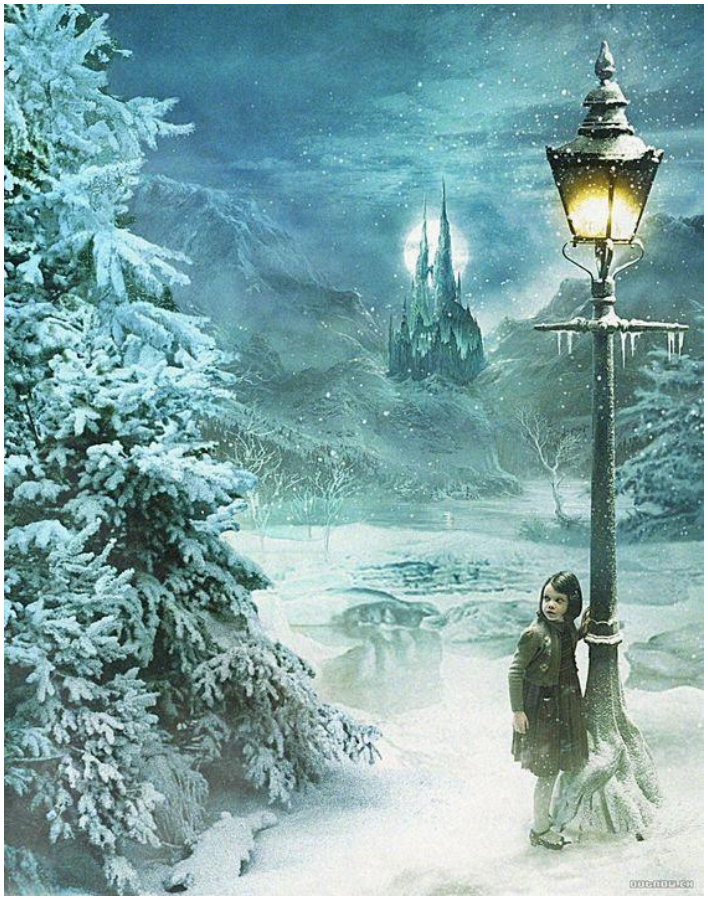

1 hour in England is 5 hours in Narnia time.

How many hours are there in a Narnia day?

WORLD BOOK DAY
4 MARCH 2021

WORLD BOOK DAY

QUESTION 16

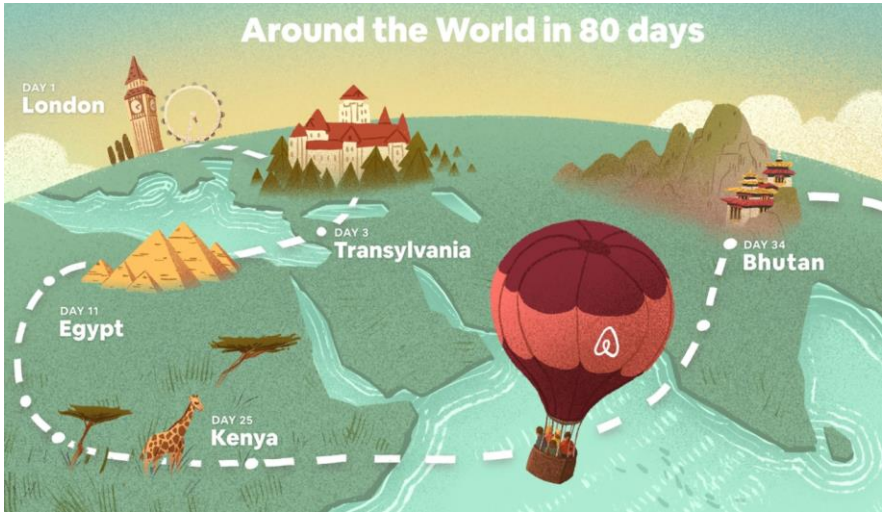

Around the world in 80 days, how far would he have travelled as a fraction in 20 days?

WORLD BOOK DAY
4 MARCH 2021

WORLD BOOK DAY

QUESTION 17

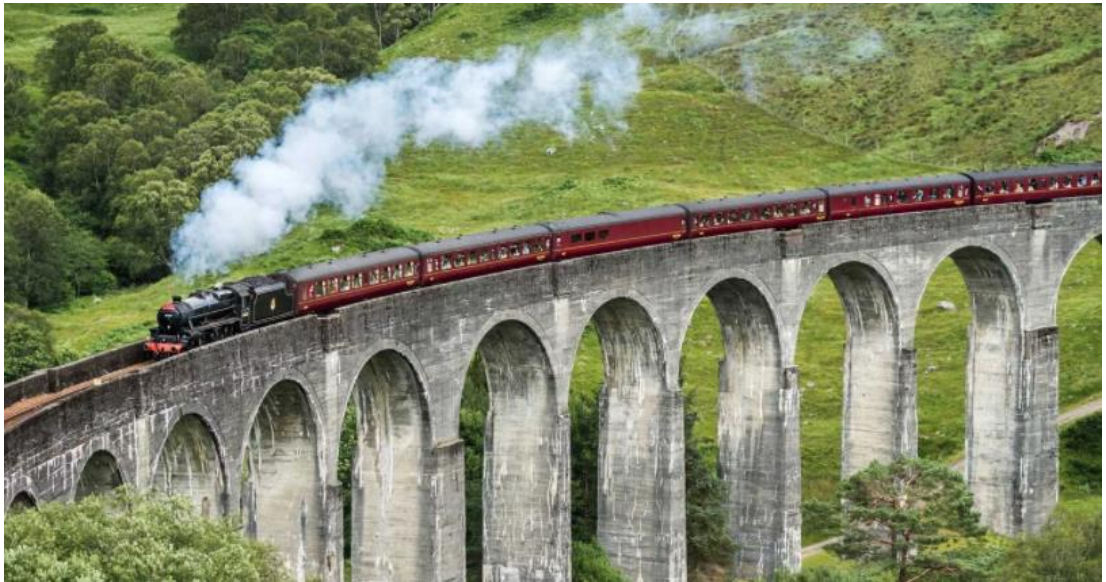

If the Hogwarts express can hold 24 children in each carriage, how many children are there in 7 carriages?

WORLD BOOK DAY
4 MARCH 2021

WORLD BOOK DAY

QUESTION 18

If the firework maker makes five boxes of fireworks each with seven fireworks inside, how many fireworks has he made altogether?

WORLD BOOK DAY

QUESTION 19

George's Marvellous Medicine Recipe:

100g Golden Syrup

200g Shampoo

500g Hot Chilli Sauce

50g Wax Polish

How much altogether?

Give your answer in kilograms

WORLD BOOK DAY
4 MARCH 2021

WORLD BOOK DAY

QUESTION 20

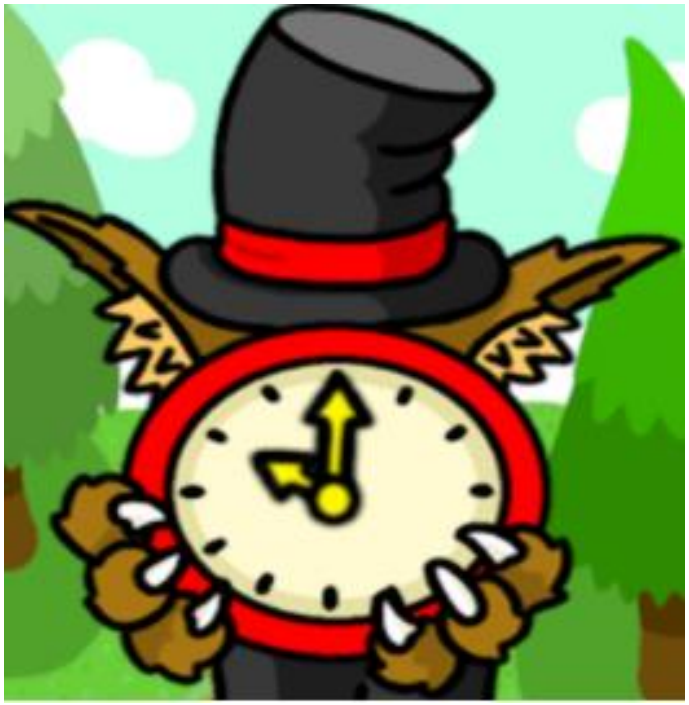

What would Mr Wolf’s dinner time be on a 24 hour clock if it was at 1pm?

WORLD BOOK DAY
4 MARCH 2021

WORLD BOOK DAY

QUESTION 21

Little Red Riding Hood set off for Grannie's house at 9:15am and arrived 25 minutes later.

What time did she arrive?

WORLD BOOK DAY
4 MARCH 2021

WORLD BOOK DAY

QUESTION 22

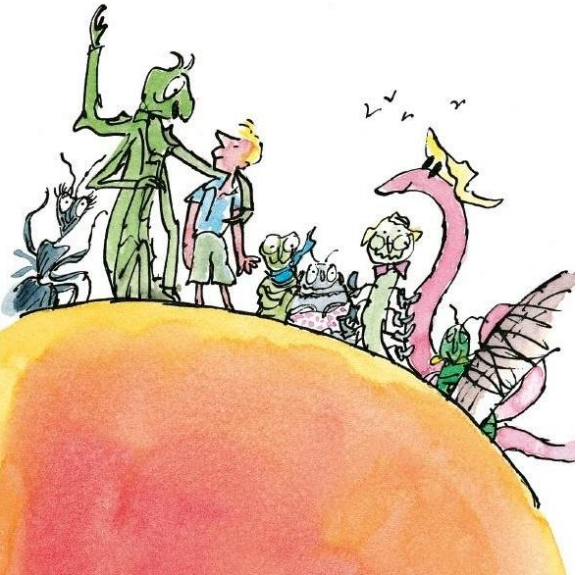

The ladybird has a peach that is 190cm tall, James has a peach that is 2m and 30cm tall.

Grasshopper's peach is exactly halfway between ladybird's and James' peach.

How tall is grasshoppers peach?

WORLD BOOK DAY

QUESTION 23

Mr Slow's friends were throwing him a birthday party.

The party was due to start at 13:15, his friends told him that it started 30 minutes earlier so that he would not be late!

What time did they tell Mr Slow?

WORLD BOOK DAY
4 MARCH 2021

WORLD BOOK DAY

QUESTION 24

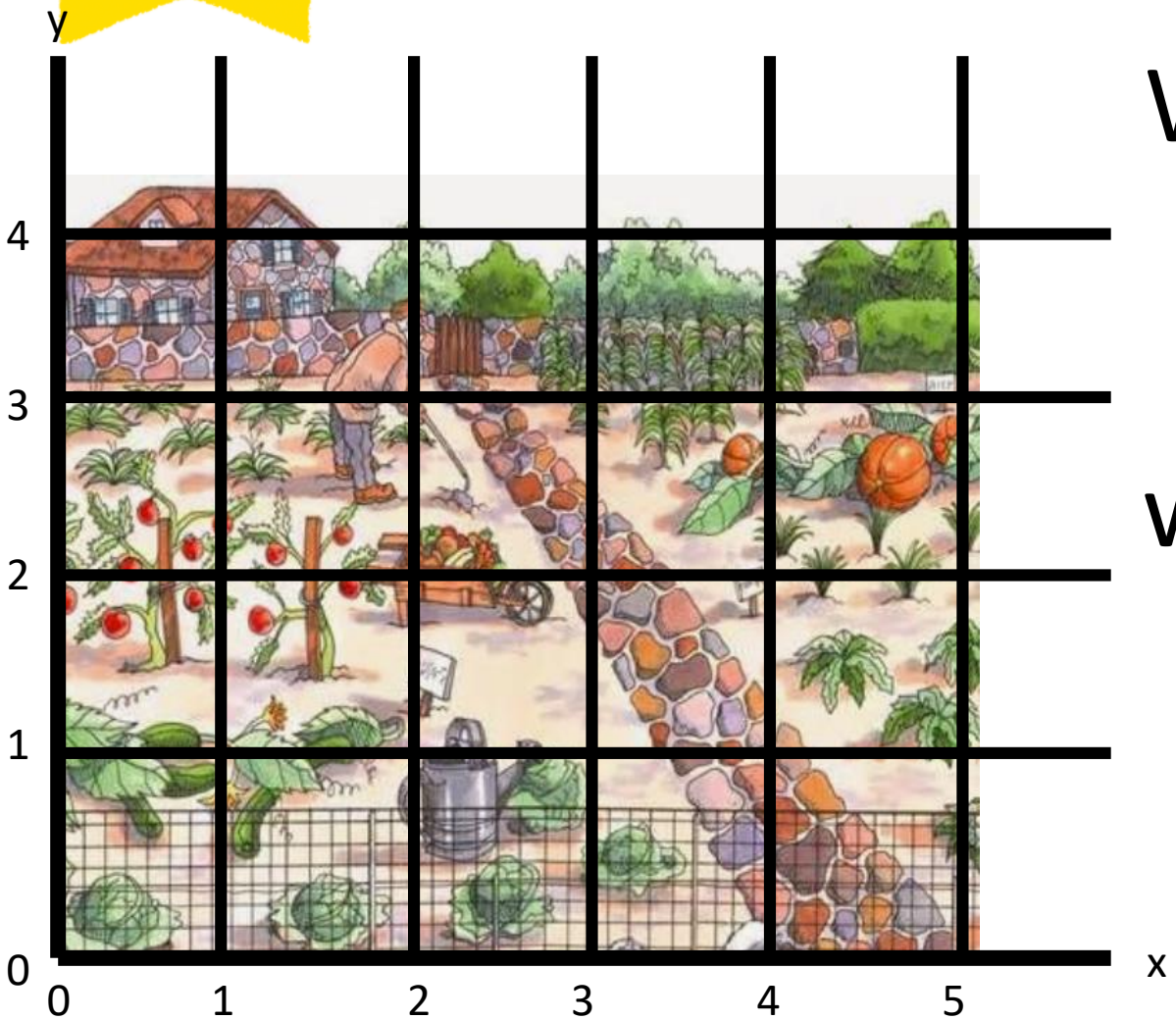

What are the coordinates for the wheelbarrow in Mr McGregor's garden?