Part A

Complete the table below (1 shape fits 2 boxes)

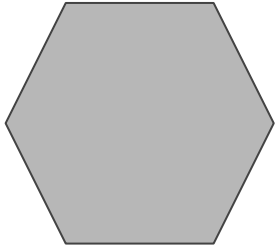

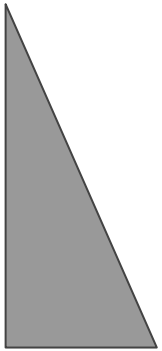

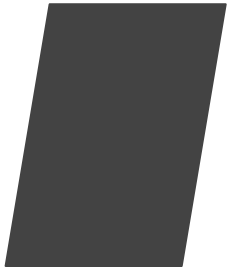

property	shape or shapes
only one right angle	
more than four angles	
at least one angle greater than a right angle	
at least one angle smaller than a right angle	

Part B

2 of these shapes are in the wrong place - can you find them?

Contains only 1 right angle	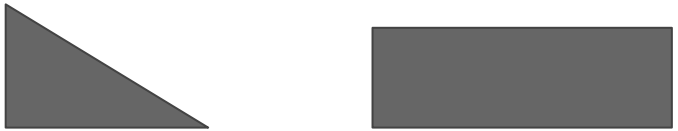
More than 4 angles	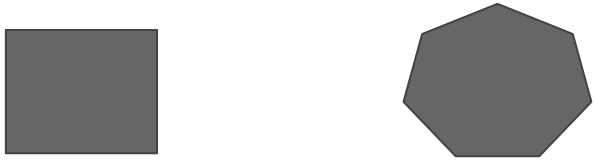
At least one acute angle	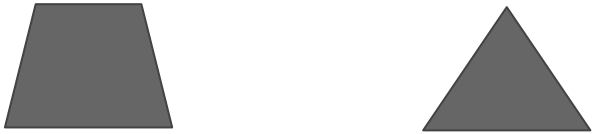
At least one obtuse angle	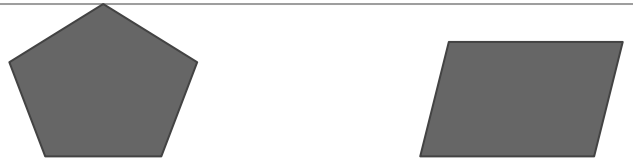

Part C

Have a go a drawing the 2-D shape from the description

1. A 3 sided-shape with only acute angles

2. A quadrilateral with only 2 right angles

3. A shape with more than 4 angles

4. A shape with 2 acute and 2 obtuse angles

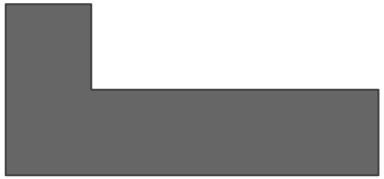

Challenge - describe this shape using as many star words as possible