Part A

1.

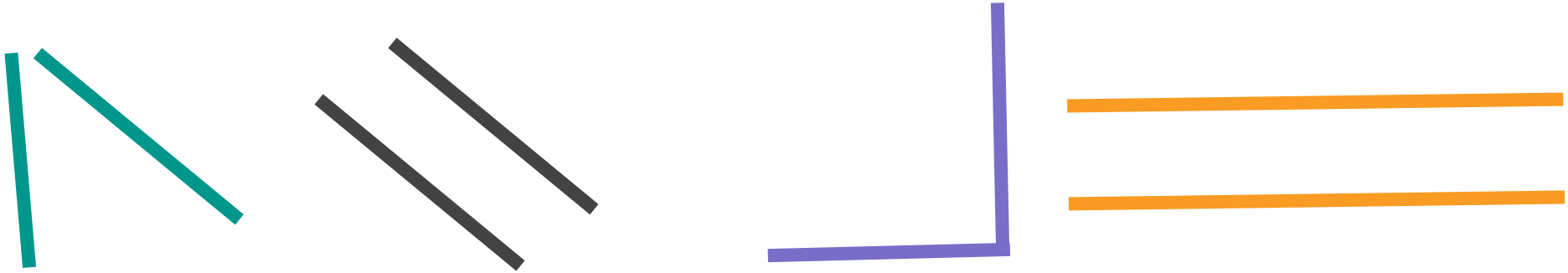

Which of these lines are parallel?

2. Spot the parallel lines in these shapes

a

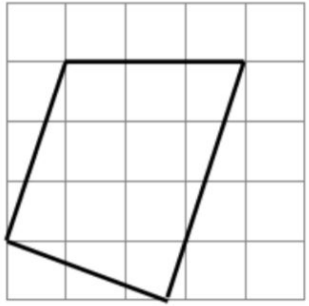

b

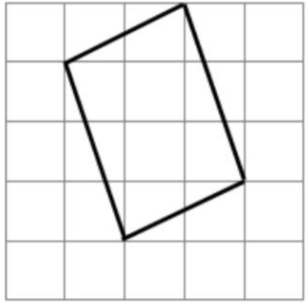

Part B

1.

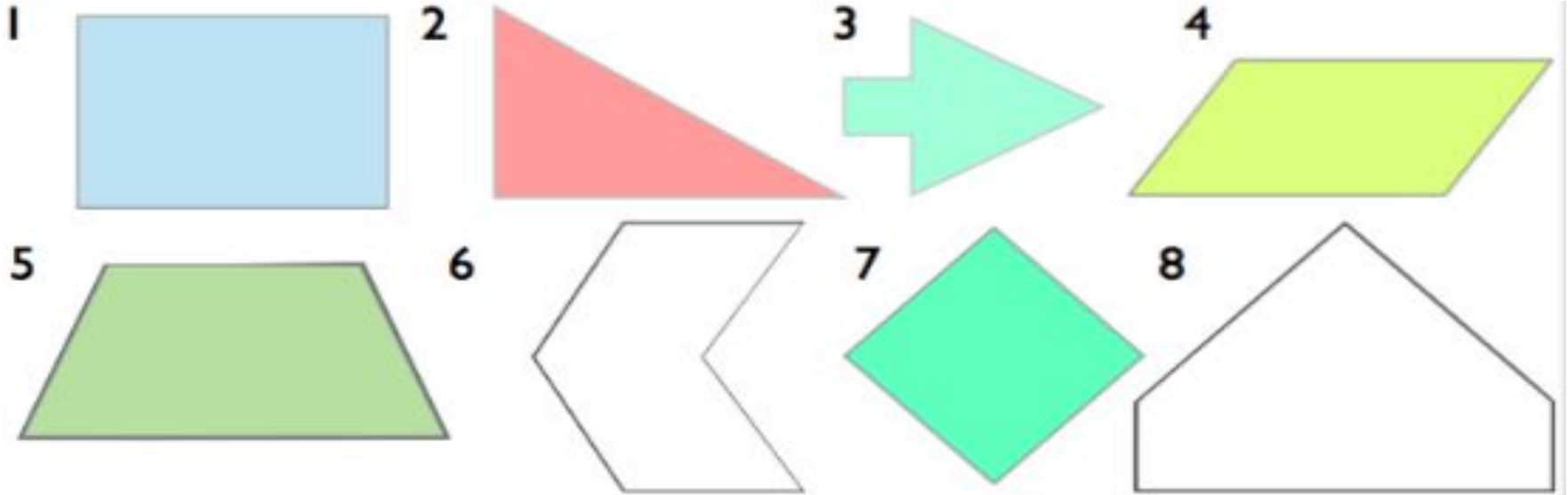

Spot the parallel lines in these shapes

2. True or false?

"Any pair of straight lines is called parallel"

Part C

Challenge -

1.

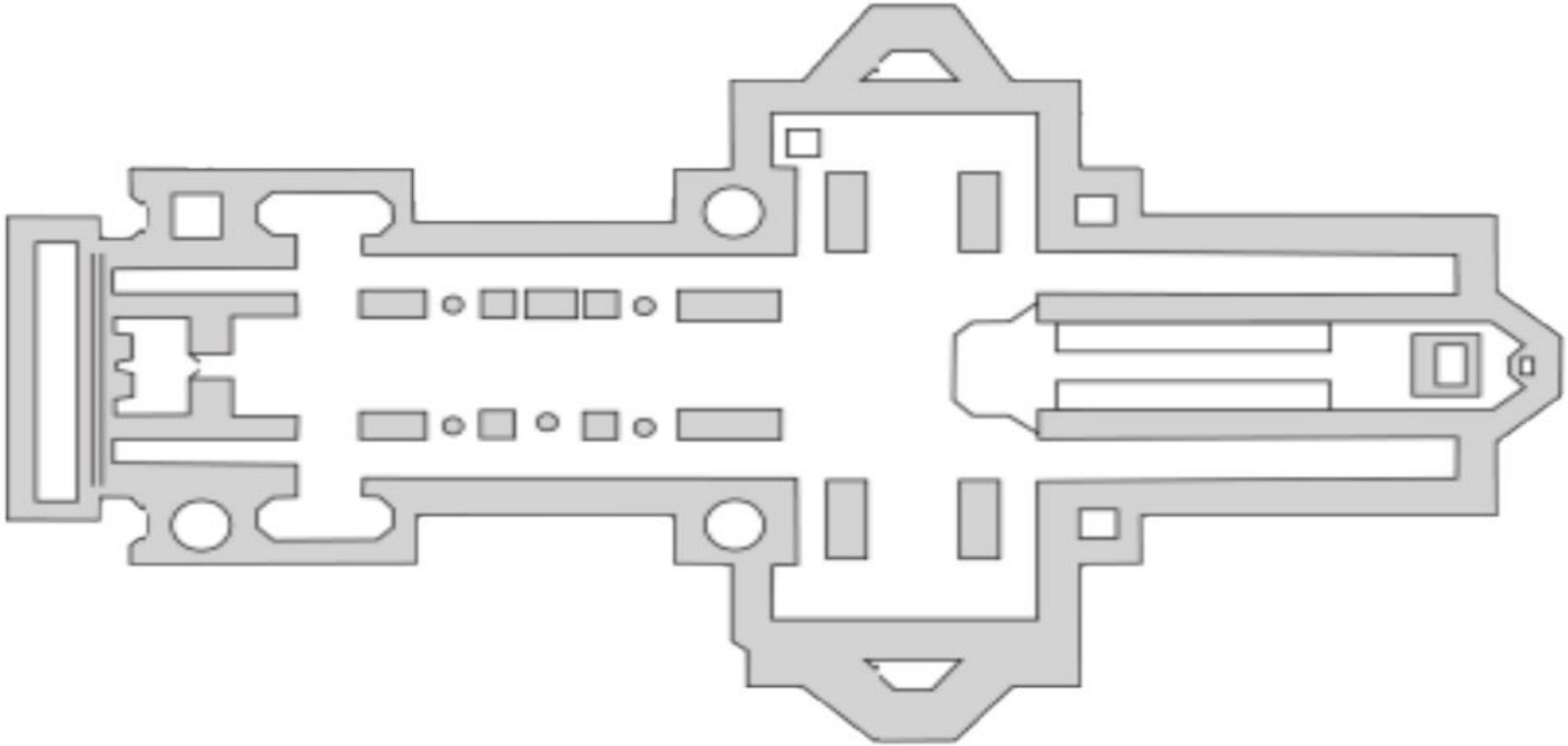

Can you spot all of the parallel lines in this picture?