Part A

1.

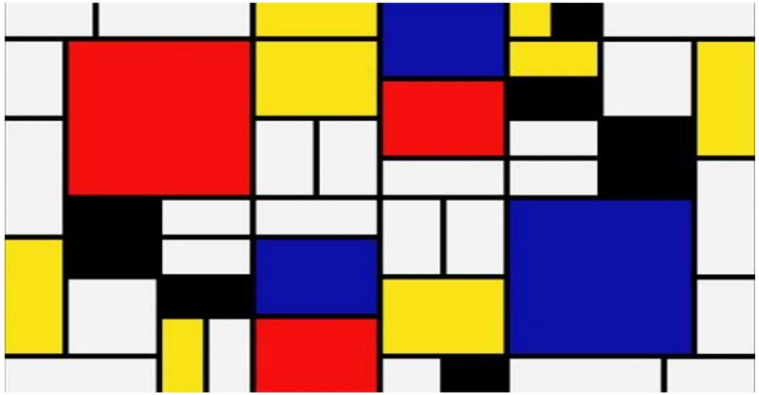

Can you spot horizontal and vertical lines in this artwork?

2.

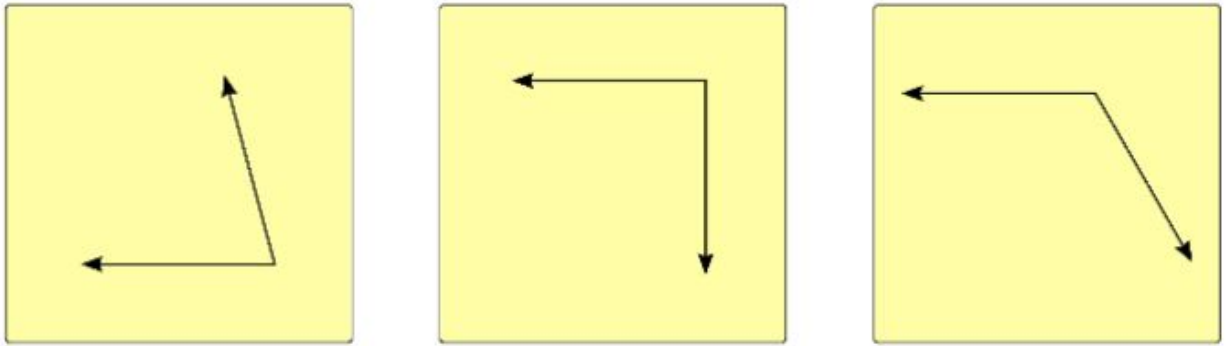

Find pairs of perpendicular lines

Part B

1.

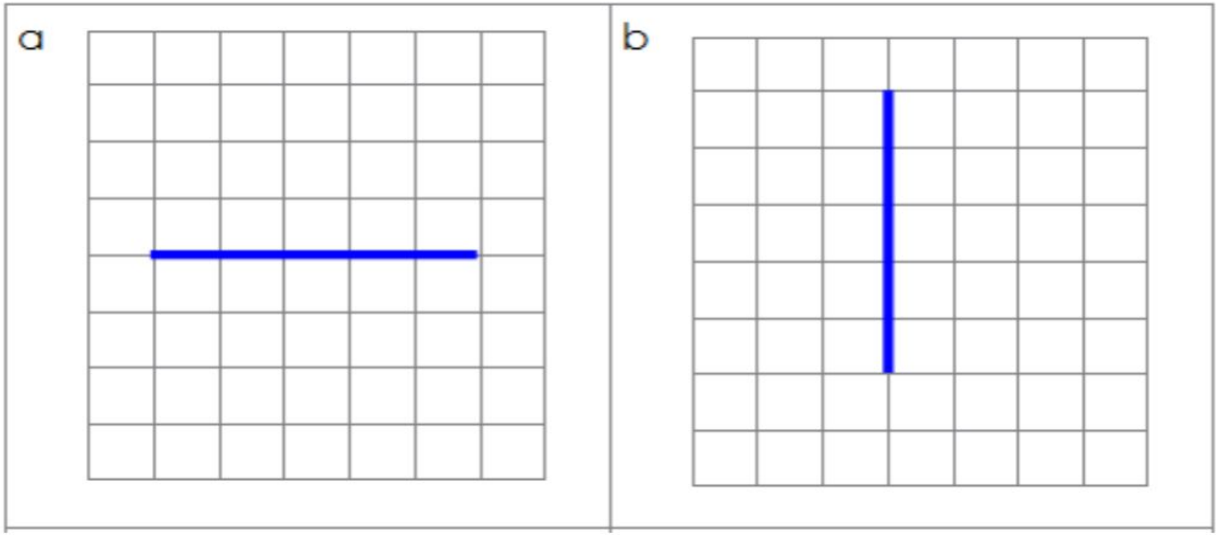

Draw lines which are perpendicular to **a** and **b**

2. True or false?

If 2 straight lines meet at a right angle they are always perpendicular

Part C - Challenge.

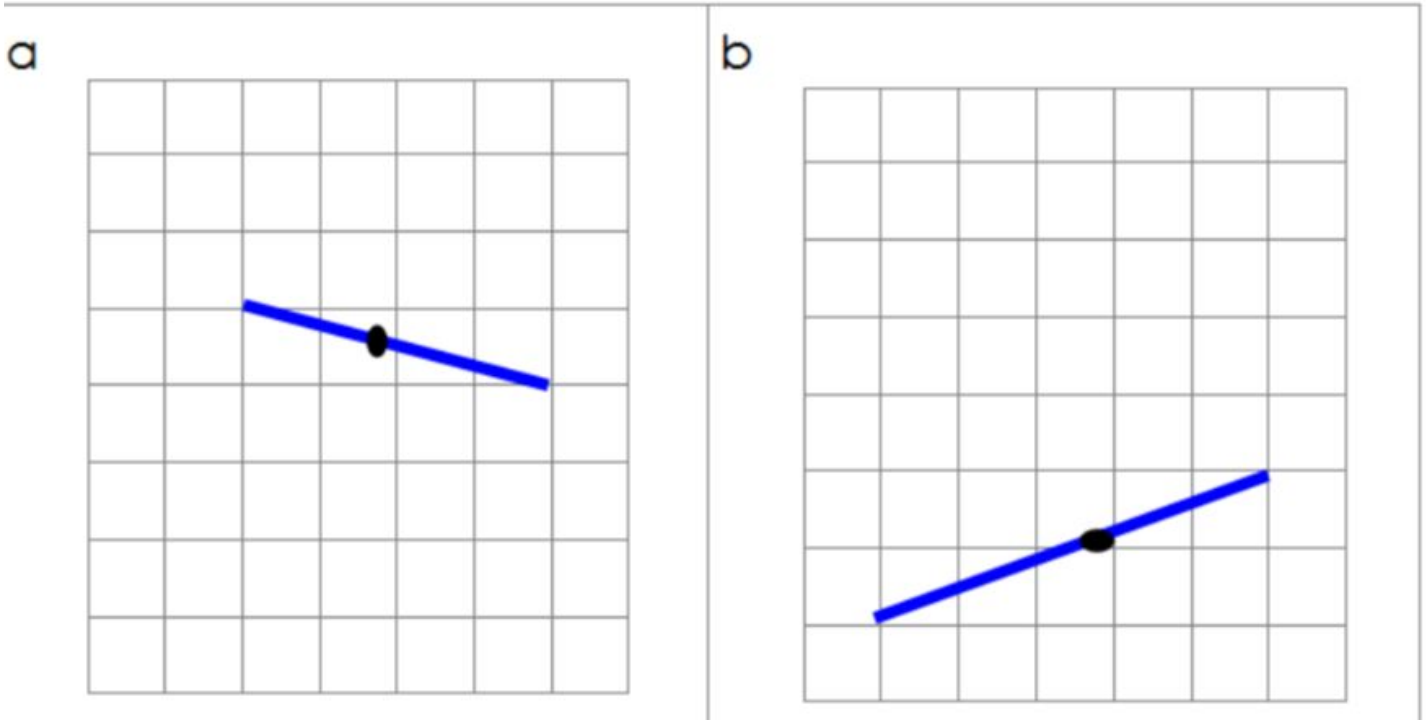

Use your right-angle checker to draw a line from the black dots which are perpendicular to the blue lines