Part A Decide which of these shapes have rights angles

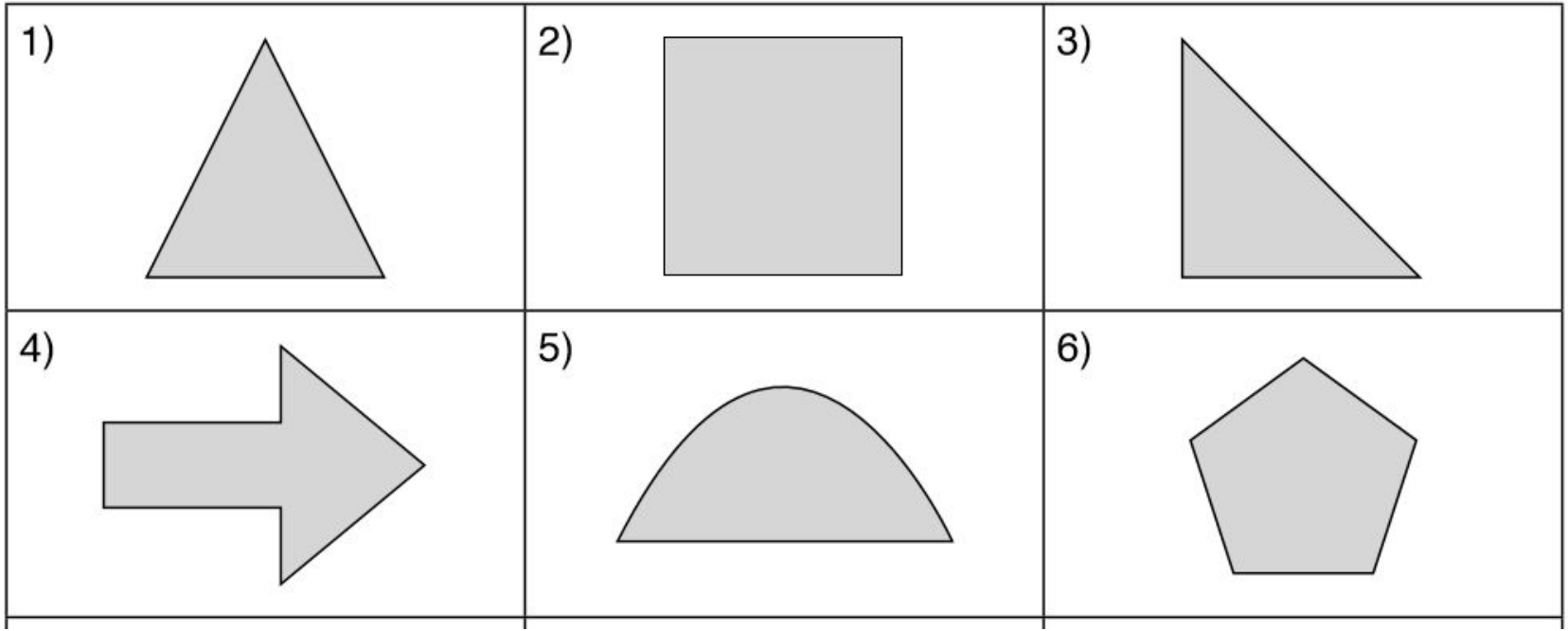

<u>Challenge</u> - Which do you think has the most right angles?

Part B

1.

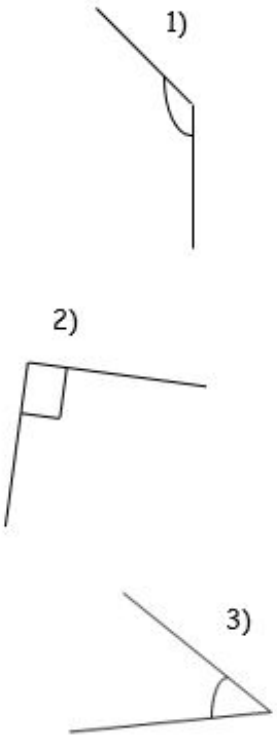

Find the right angle below

2.

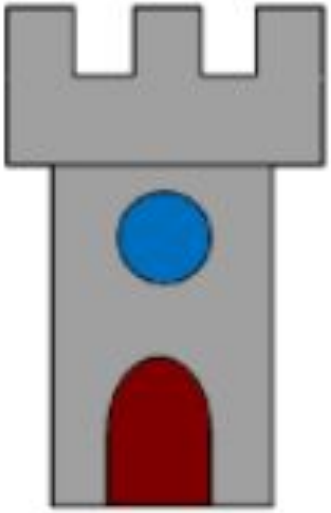

Circle all the right angles in this picture

<u>Challenge</u> - Draw shapes that have 1, 2, and 4 right angles