Maths

# Angles and Shape:
# To draw perpendicular lines

## Independent Activity

Miss Brinkworth

# Part A

1.

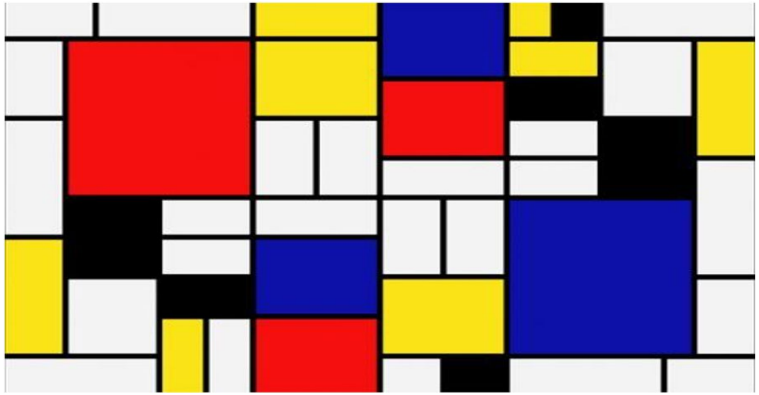

Can you spot horizontal and vertical lines in this artwork?

2.

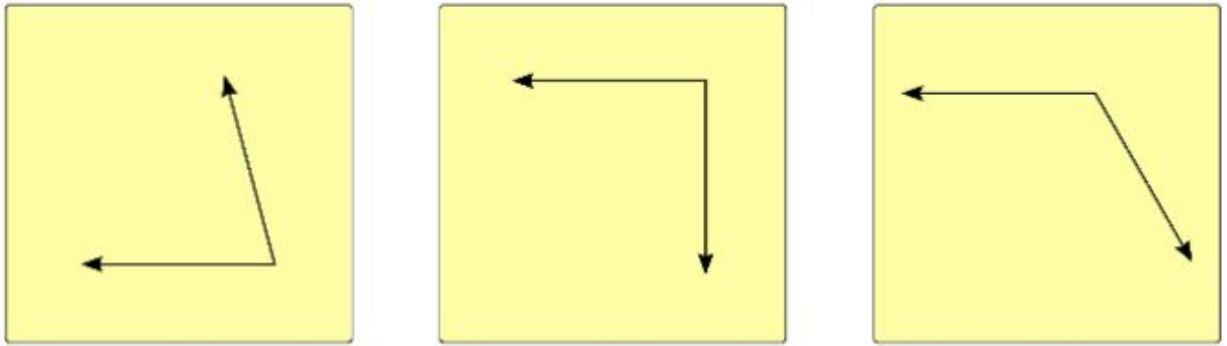

Find pairs of perpendicular lines

# Part B

1.

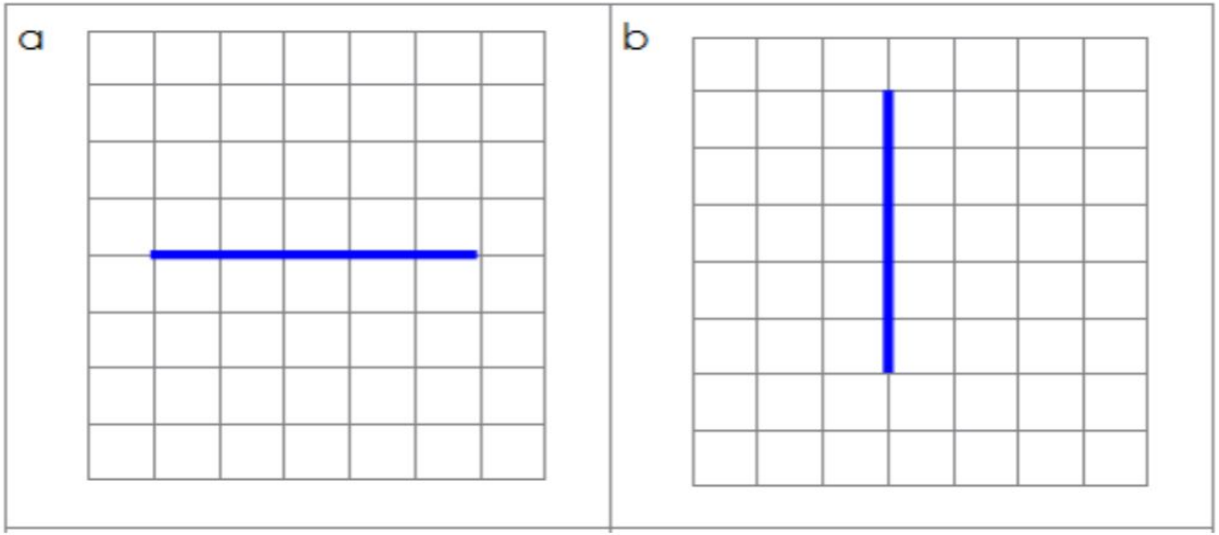

Draw lines which are perpendicular to **a** and **b**

2. True or false?

If 2 straight lines meet at a right angle they are always perpendicular

# Part C - Challenge.

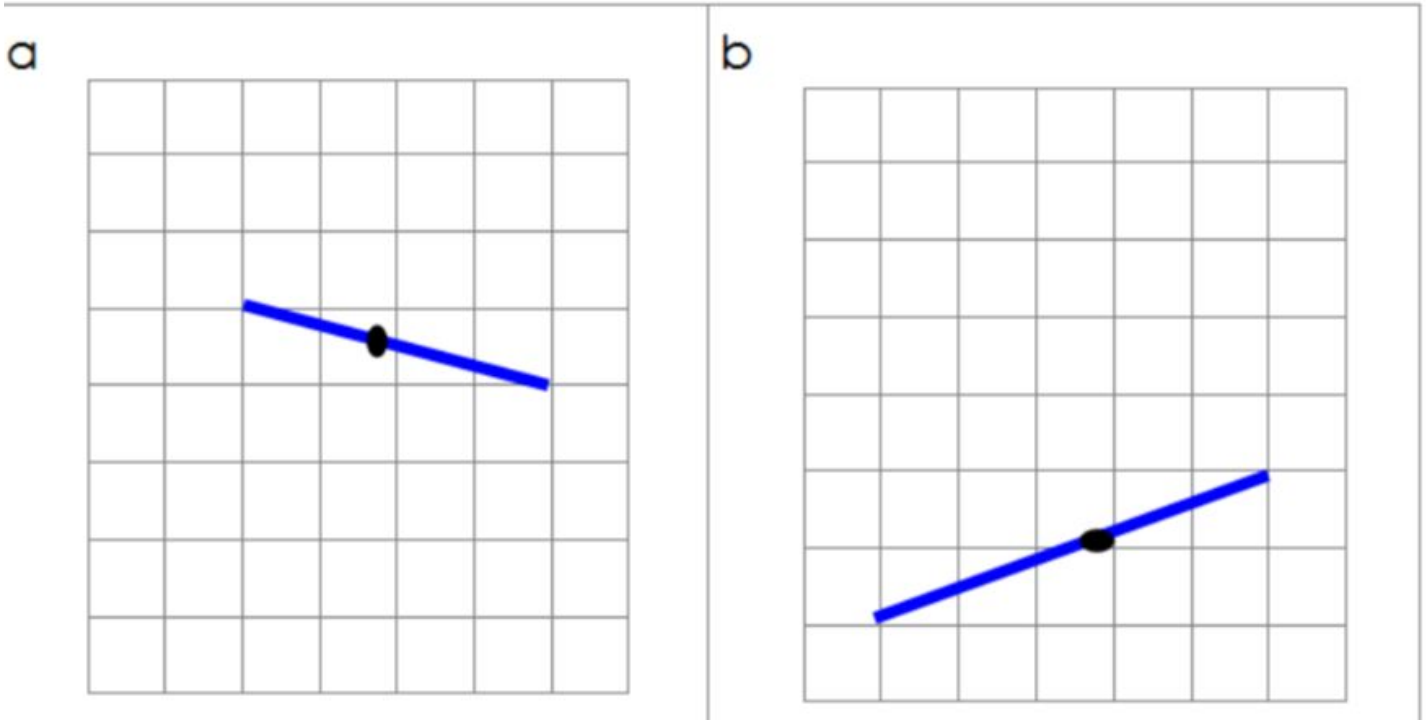

**Use your right-angle checker to draw a line from the black dots which are perpendicular to the blue lines**