Mathematics

To identify, complete and continue number patterns, adding or subtracting 1 or 2

Miss Charlton

Independent task

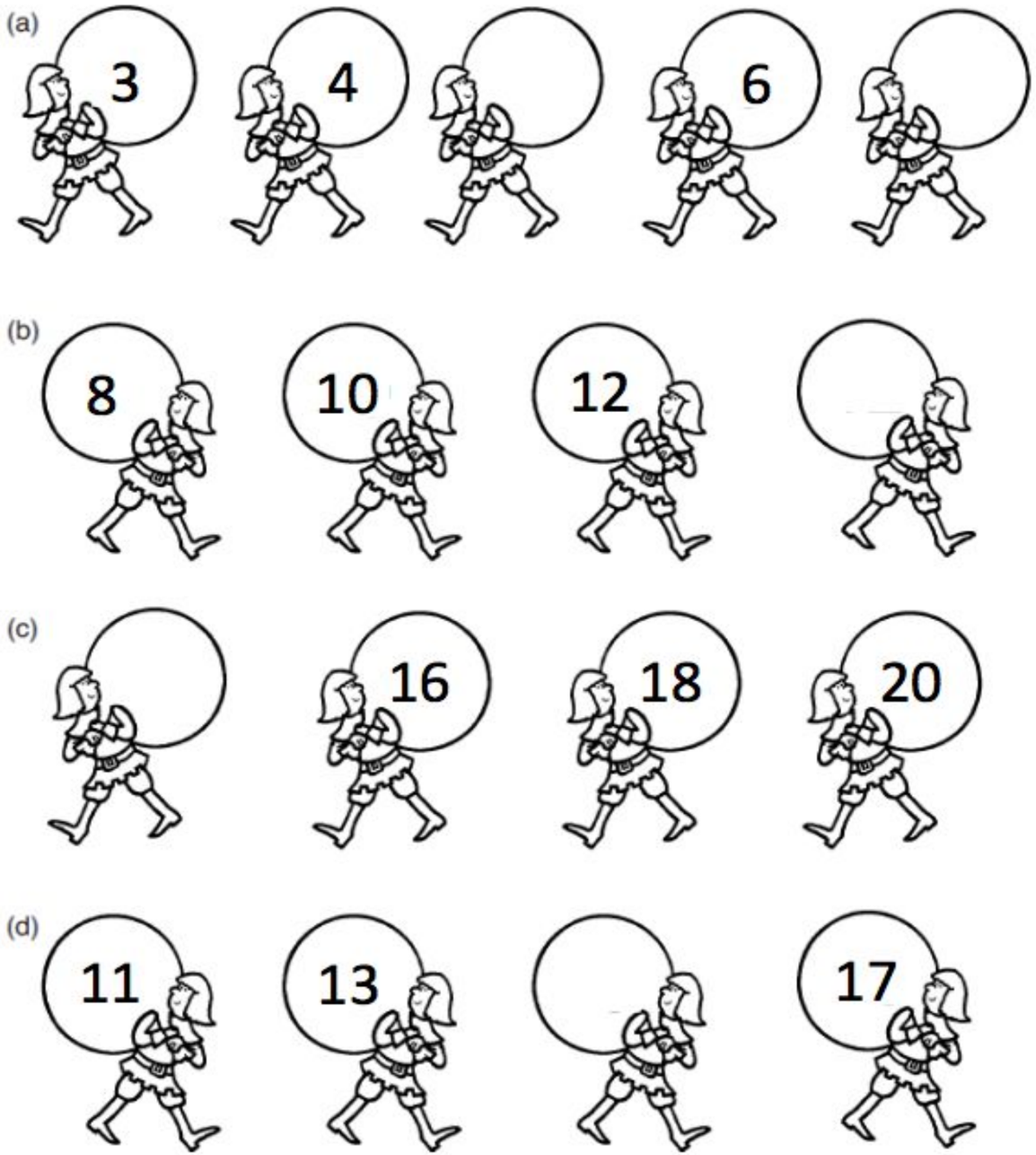

Can you figure out the number pattern?

Answers

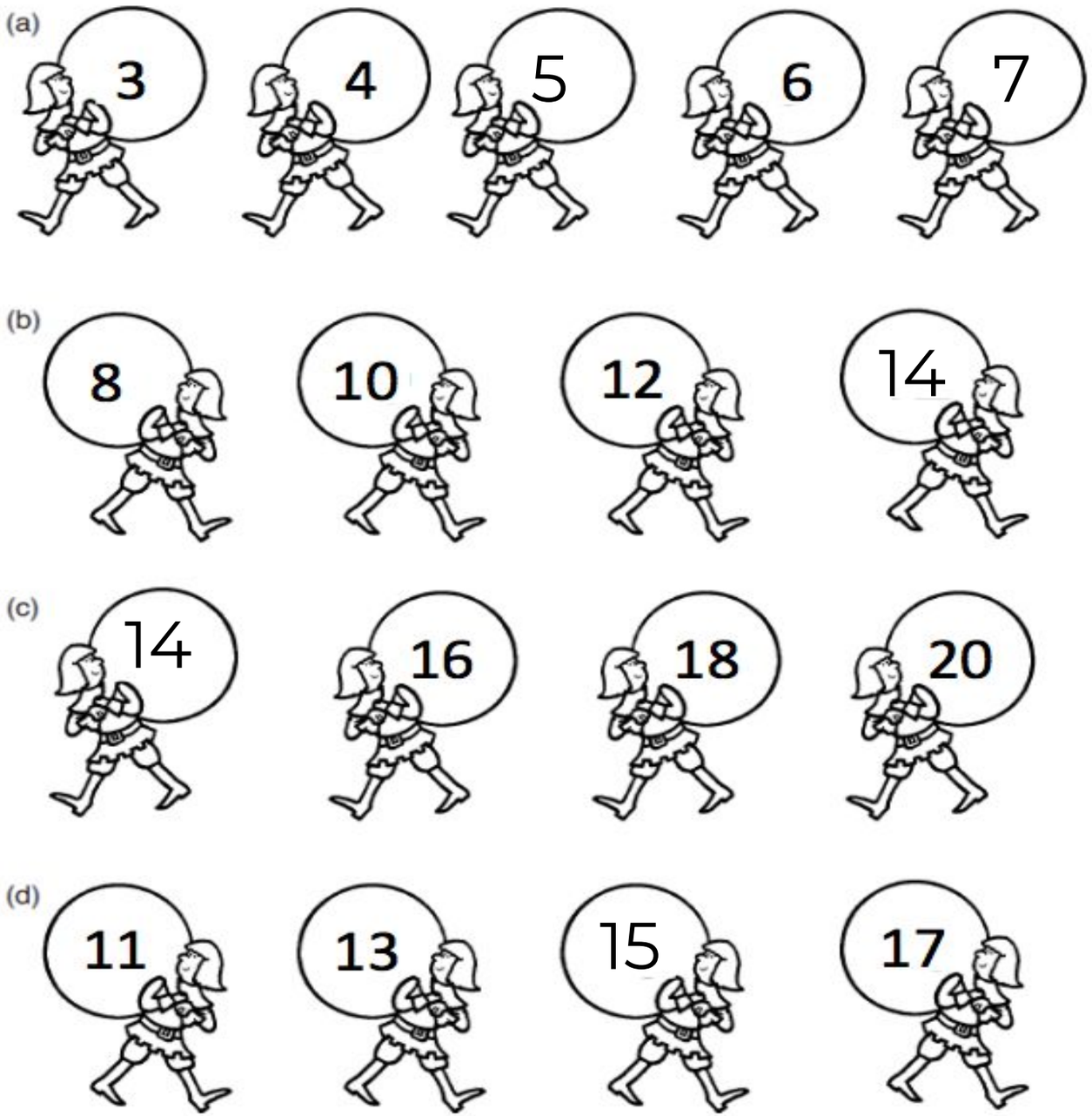