Mathematics

Year 6

Missing angles and length:
Find the value of missing angles in quadrilaterals.

Independent Task

Miss Parsons

Question 1

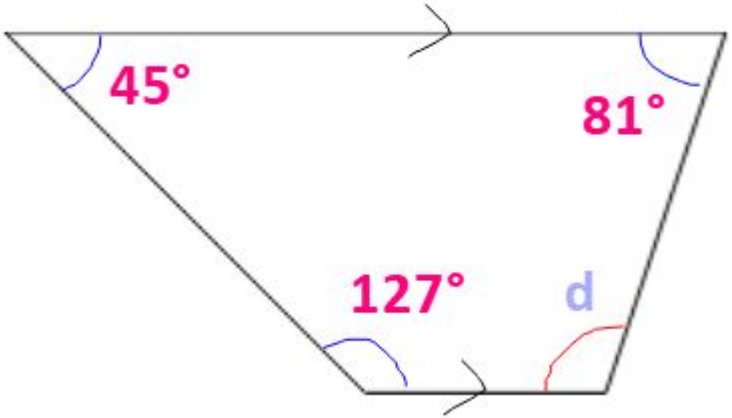

Calculate the size of angle d.

Question 2

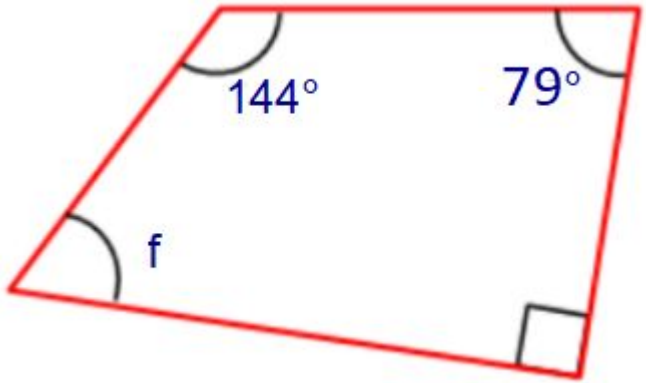

Calculate the size of angle f.

Question 3

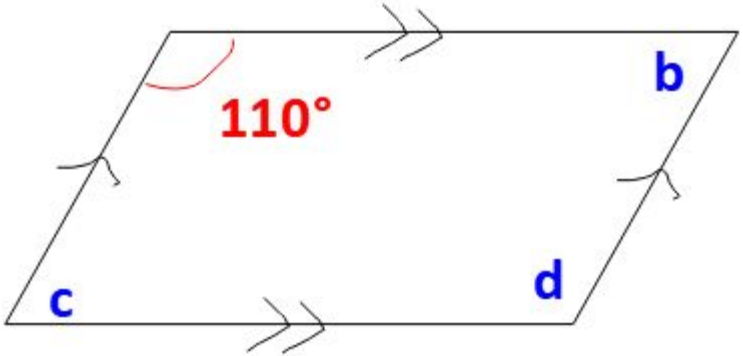

Calculate the size of angles b, c and d.

Question 4

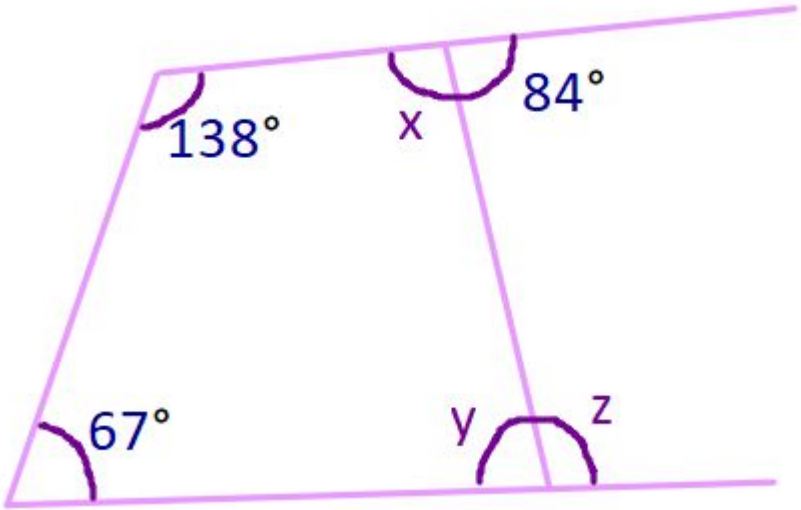

Calculate the size of angles x, y and z.

Question 5

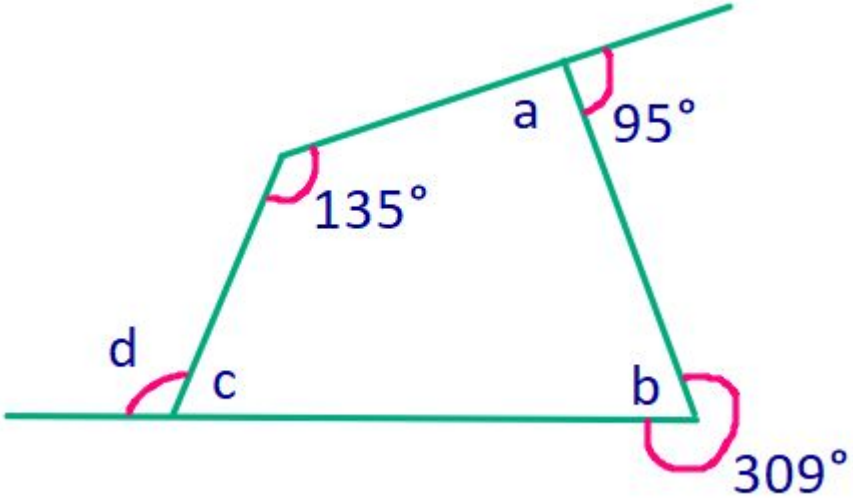

Calculate the size of angles a, b, c and d.
Hint: work them out in alphabetical order.