Learning Objective: I can subtract by crossing 10

Using the number lines below can you work out the answers to these calculations.

1)

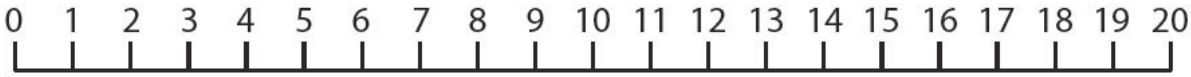

12 – 7 =

2)

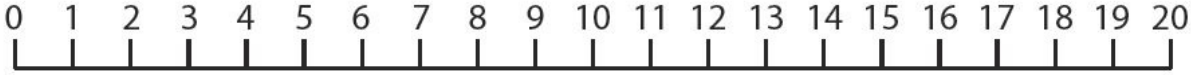

16 – 9 =

3)

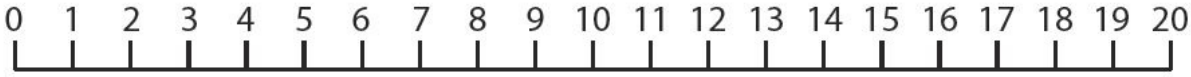

15 – 8 =

4)

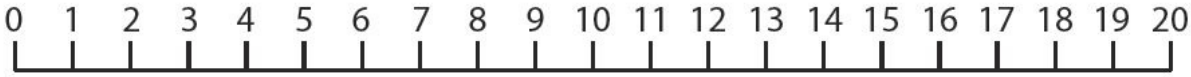

12 - 6 =

5)

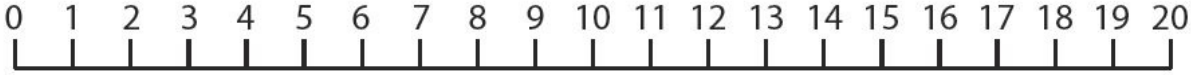

11 – 9 =