1) Write the time shown underneath each clock. Use this labelled clock to help.

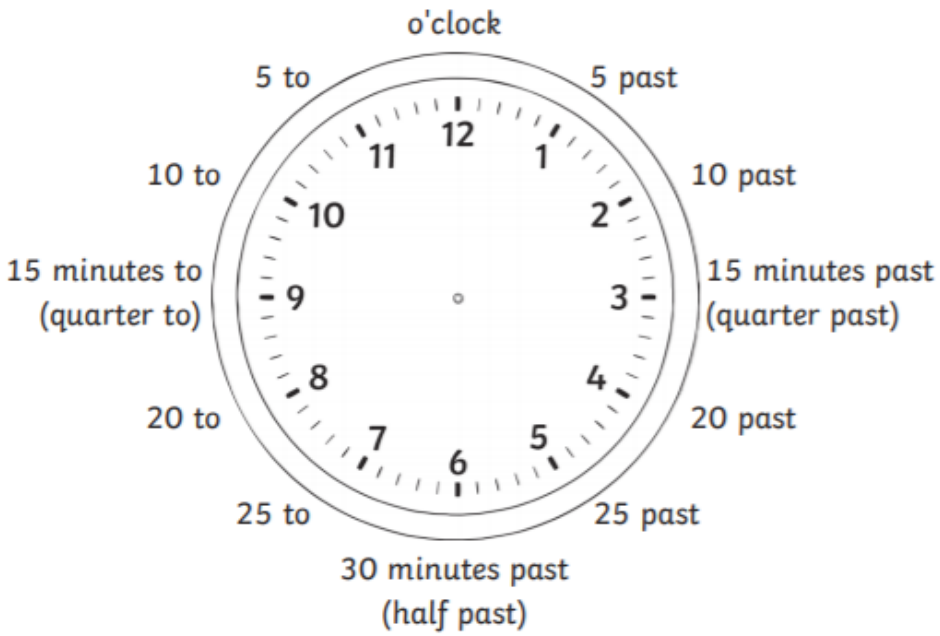

a)

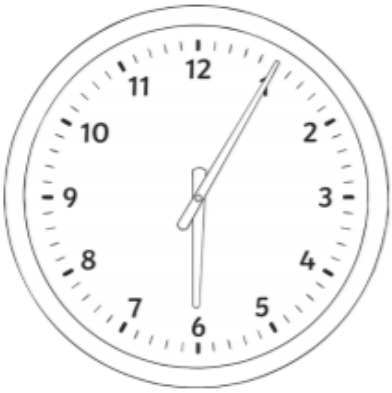

b)

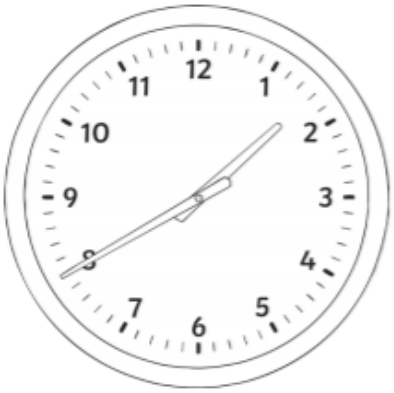

c)

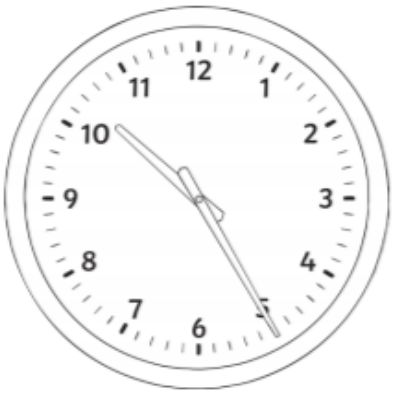

d)

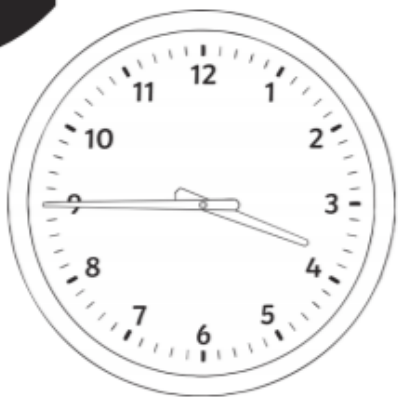

e)

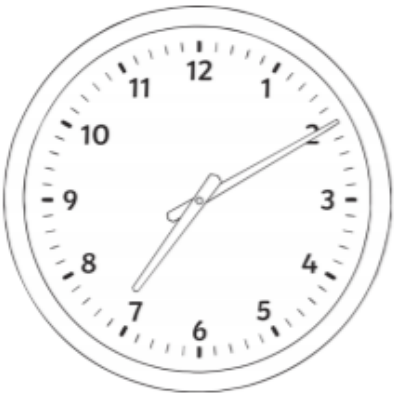

f)

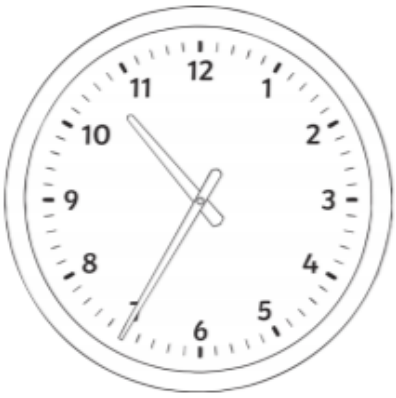

2) Draw hands on each clock to show the time.

a)

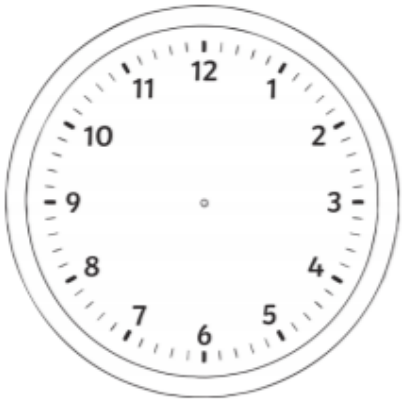

quarter to 6

b)

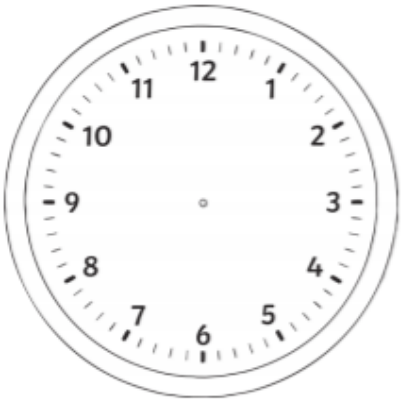

5 to 9

c)

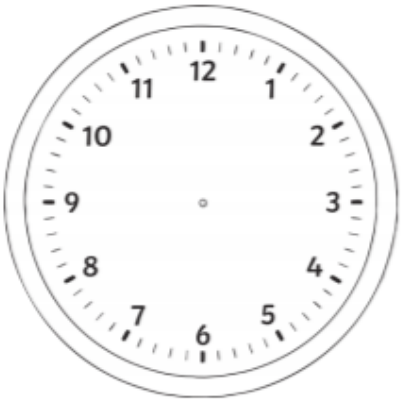

20 past 11

d)

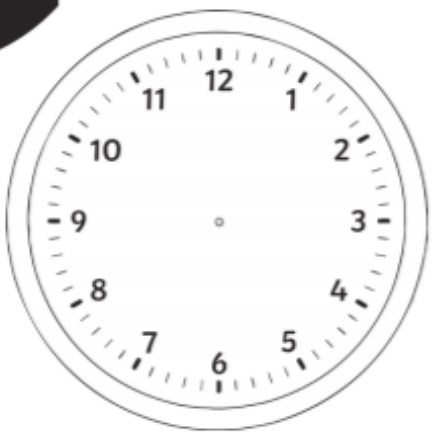

10 to 5

e)

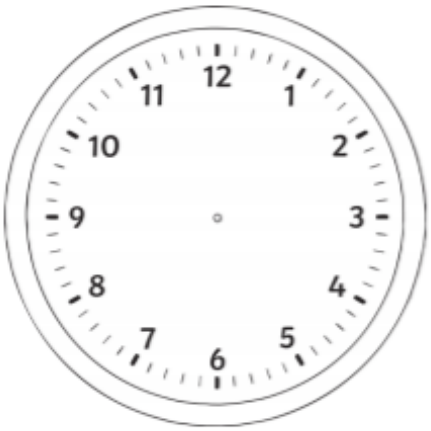

25 past 12