Part A

1) Which of these show 3-D shapes?
2)

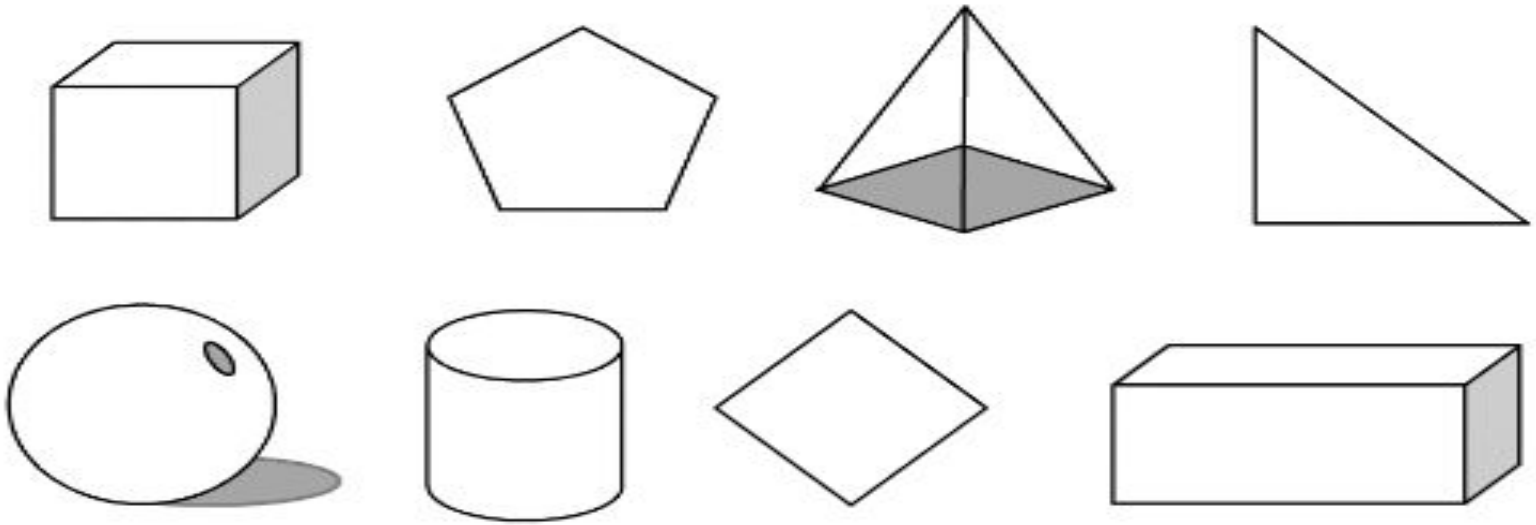

Name the 3-D shapes you can see

Challenge - Which 3-D shapes we have looked at today are missing?

Part B - match the description to the 3-D shape and name it

This shape has five faces. It has eight edges and five vertices.	•	•	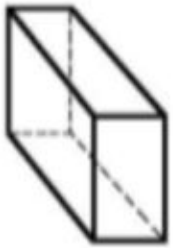
This shape has eight vertices, six square faces and twelve edges.	•	•	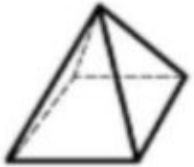
This shape has three pairs of parallel rectangular faces.	•	•	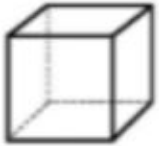