Fractions

True or False?

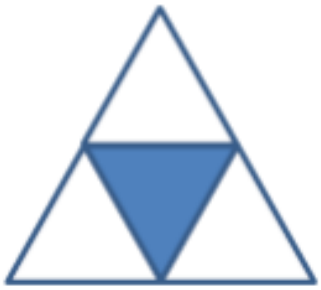

$\frac{1}{3}$ of the shape is shaded.

Can you explain whether this is true or false?

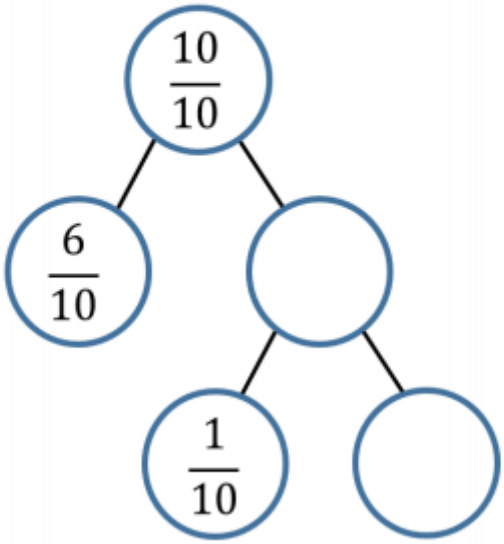

Fill in the missing values.
Explain how you got your answers.

Fractions

Teddy says,

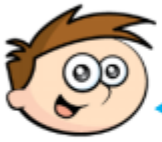

I have one pizza cut into 6 equal pieces. I have eaten $\frac{6}{6}$ of the pizza.

Does Teddy have any pizza left?
Explain your answer.

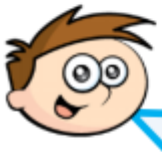

Teddy is counting in tenths.

Seven tenths, eight tenths, nine tenths, ten tenths, one eleventh, two elevenths, three elevenths...

Can you spot his mistake?