Make equal groups

1

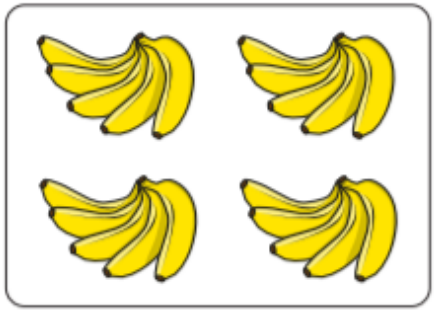

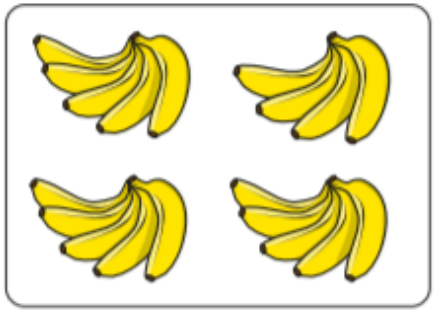

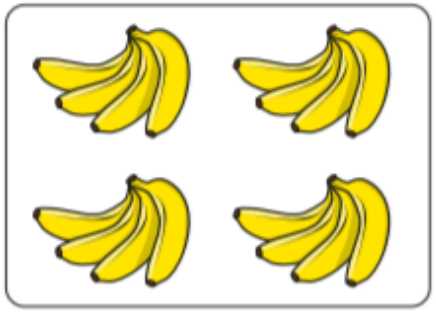

Match the pictures to the labels.

equal groups

unequal groups

2 Complete the sentences.

a)

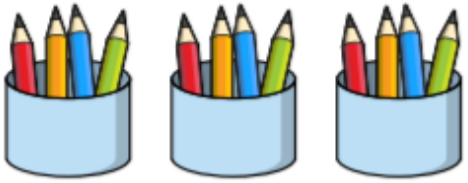

There are ☐ equal groups of ☐

b)

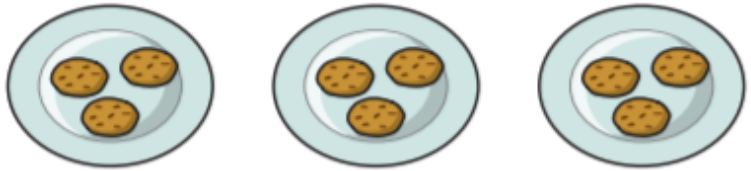

There are ☐ equal groups of ☐

3 Kim is drawing 5 equal groups of 6
Finish Kim's drawing.

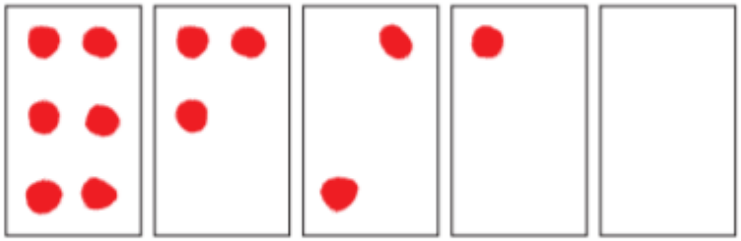

4 Ron and Mo have some cherries.

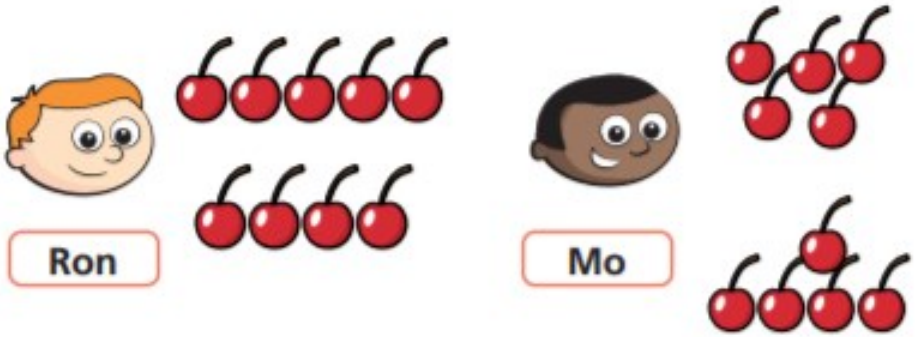

Who has made equal groups?

How do you know?

5 Use objects in your classroom to make these groups.

- 5 equal groups of 3
- 3 equal groups of 5
- 4 equal groups of 6
- 2 equal groups of 10

Talk about your answers.

ANSWERS

Make equal groups

1

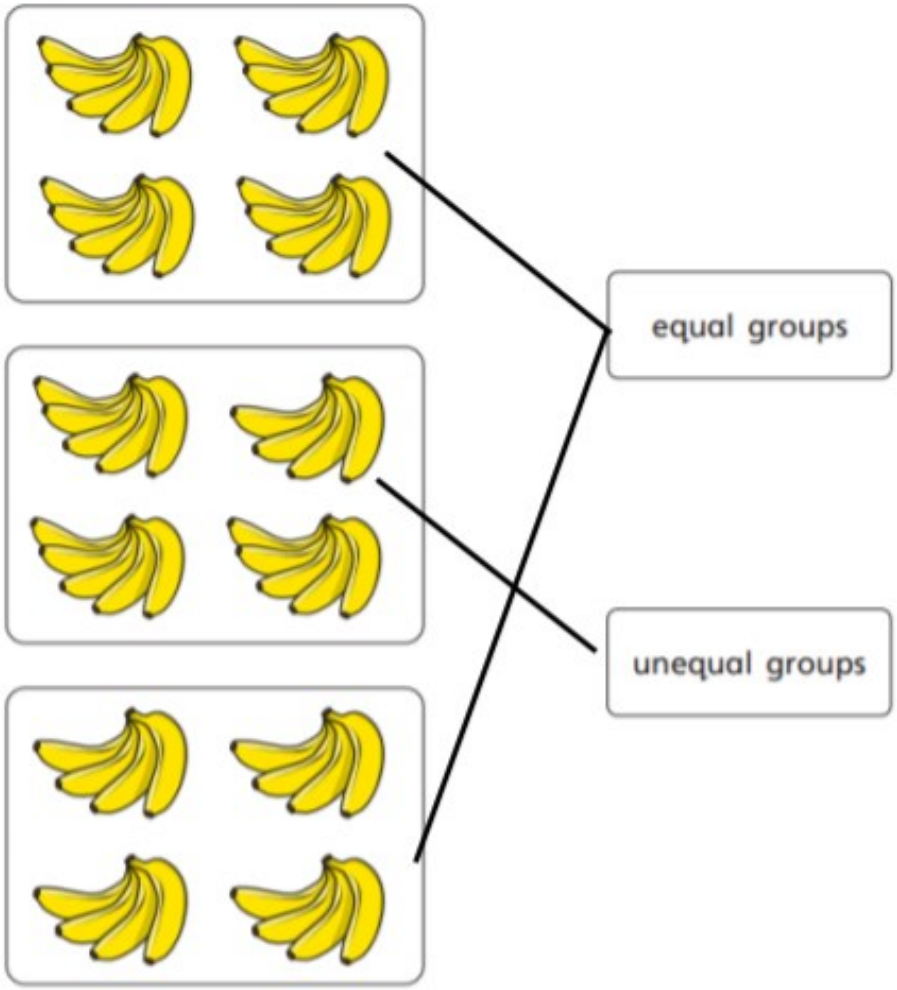

Match the pictures to the labels.

2 Complete the sentences.

a)

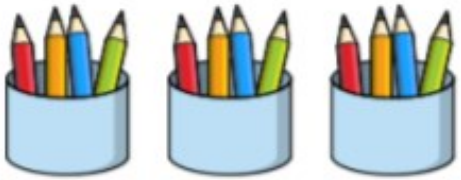

There are 3 equal groups of 4

b)

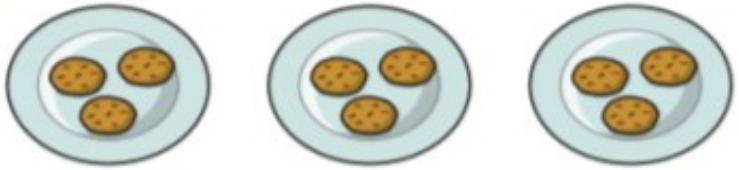

There are 3 equal groups of 3

3 Kim is drawing 5 equal groups of 6
Finish Kim's drawing.

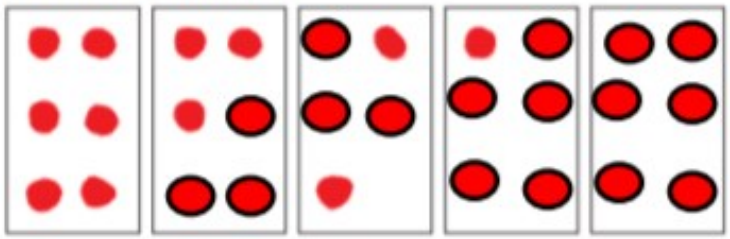

4 Ron and Mo have some cherries.

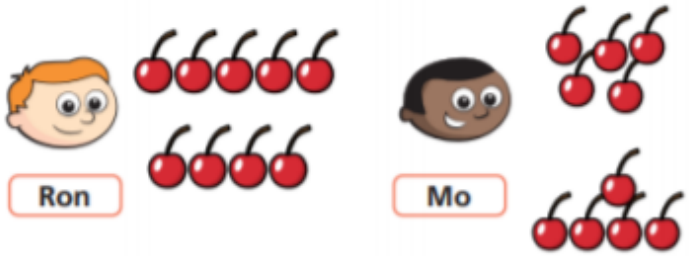

Who has made equal groups?

How do you know?

Mo

Mo has 2 equal groups of 5. Ro has 1 group of 5 and 1 group of 4 which isn't equal.

5 Use objects in your classroom to make these groups.

- 5 equal groups of 3
- 3 equal groups of 5
- 4 equal groups of 6
- 2 equal groups of 10

Use objects that you have at home to make these. Here are some ideas

Toys, pasta, .tea bags, sweets, cornflakes

Talk about your answers.