1)

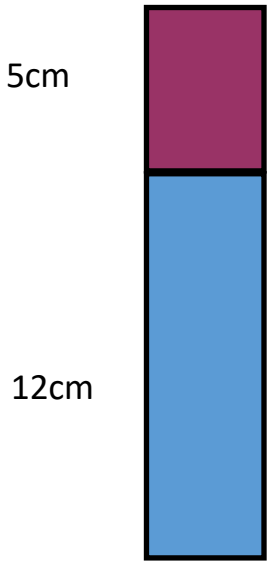

Emily builds a tower that is 12cm tall. Peter adds 5cm more. What is the total height of the tower?

2)

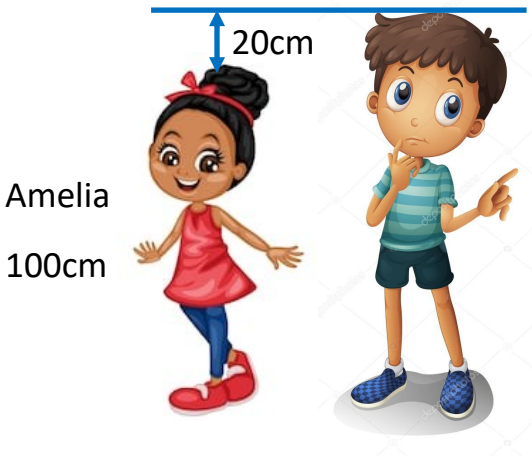

Amelia is 100cm tall. Her brother is 20cm taller. How tall is her brother?

3)

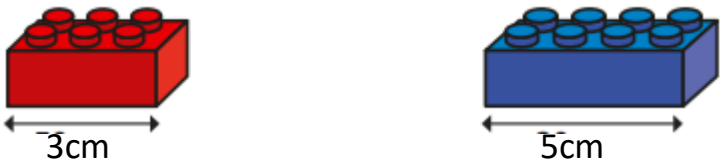

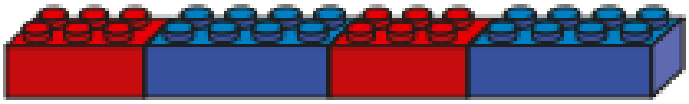

Red bricks are 3cm long and blue bricks are 5cm long. Whitney made this pattern. How long is her pattern?

Whitney's pattern is _____cm long.

4) Can you add these measurements?

A) 11cm + 6 cm =

B) 19cm + 3cm =

C) 6cm + 21cm =

D) 31cm + 31cm =

Challenge: 5m + 9m =